VIRGINIA STANDARDS OF LEARNING

Spring 2007 Released Test

UNITED STATES HISTORY: 1877 to the PRESENT

Form H0117, Core 1

Property of the Virginia Department of Education

©2007 by the Commonwealth of Virginia, Department of Education, P.O. Box 2120, Richmond, Virginia 23218-2120. All rights reserved. Except as permitted by law, this material may not be reproduced or used in any form or by any means, electronic or mechanical, including photocopying or recording, or by any information storage or retrieval system, without written permission from the copyright owner. Commonwealth of Virginia public school educators may reproduce any portion of these released tests for non-commercial educational purposes without requesting permission. All others should direct their written requests to the Virginia Department of Education, Division of Student Assessment and School Improvement, at the above address or by e-mail to Student_Assessment@doe.virginia.gov.

Page 8, item 8: Courtesy of NARA (ARC # 559092)
Page 15, item 19: Courtesy of Franklin D. Roosevelt Library/NARA Image # 195538
Page 17, item 22: Courtesy of Truman Library

Directions

Read each question and choose the best answer. Then mark the space on your answer document for the answer you have chosen.

SAMPLE

What did the Wright brothers invent?

A Automobile
B Sewing machine
C Airplane
D Water pump

GO ON

1 The invention of electric lighting and telephone service increased —

A immigration
B westward expansion
C racial segregation
D industrial growth

2 According to Booker T. Washington, what would help African Americans gain equality?

F Holding protests and strikes
G Learning skills and trades
H Working longer and harder
J Attending meetings and elections

3

Continental United States

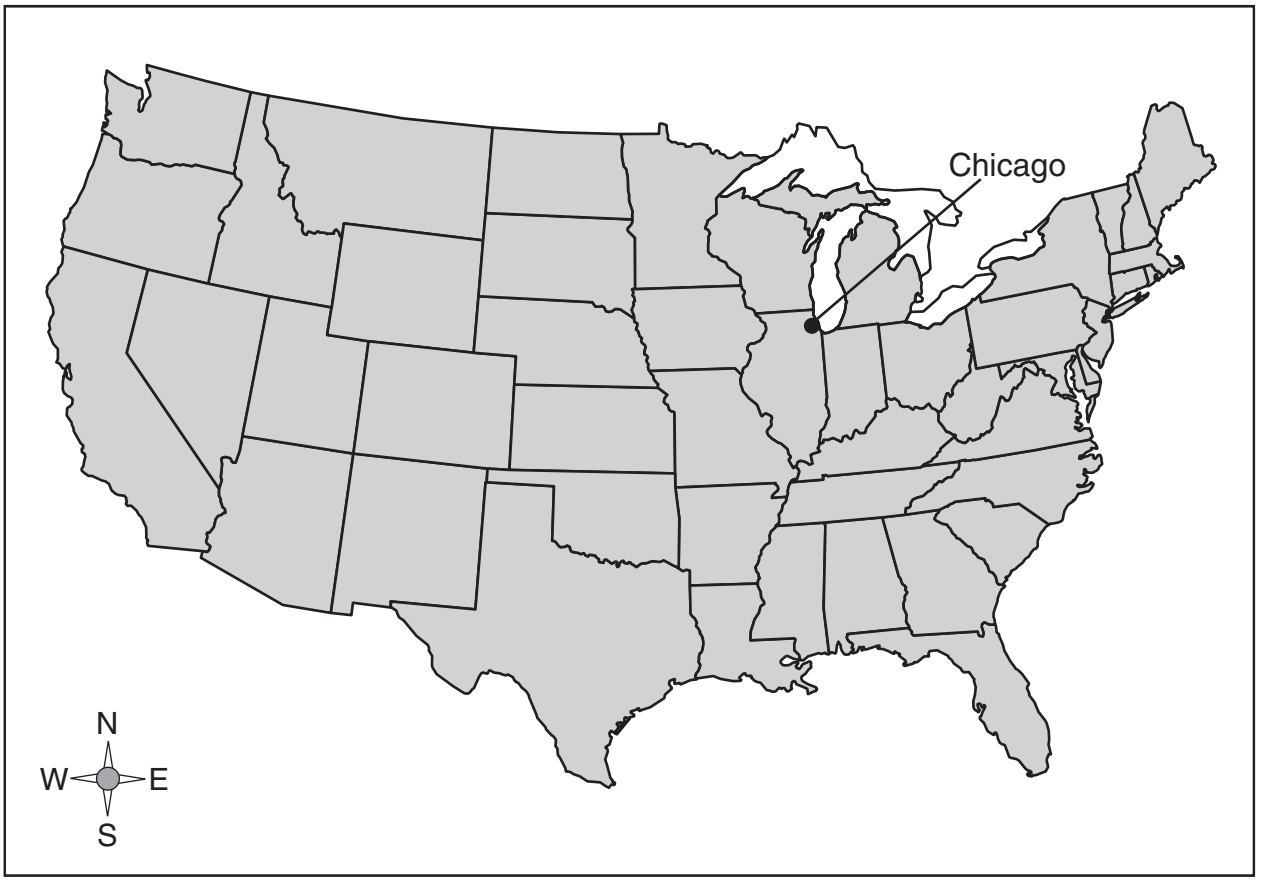

Which industry contributed to the growth of this city?

A Meatpacking

B Steel

C Automobile

D Cotton

4 After Reconstruction, the system of segregation was supported by —

F civil rights laws
G Jim Crow laws
H Prohibition laws
J immigration laws

5

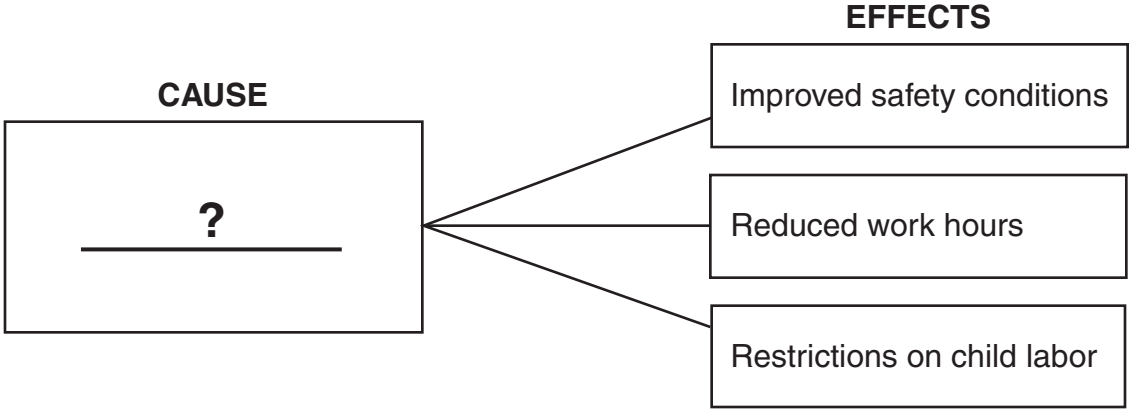

Which of the following *best* completes this diagram?

A Assembly line
B Women's suffrage movement
C Progressive reforms
D Mechanization of agriculture

6 The purpose of the 18th Amendment was to —

F stop alcohol sales
G grant women suffrage
H prevent child labor
J raise factory wages

7

> In 1890, Janie Porter Barrett, an African-American teacher, established the Locust Street Social Settlement House in Hampton, Virginia, to help poor African Americans.

Janie Porter Barrett modeled her settlement house on the one founded by —

A Eleanor Roosevelt
B Georgia O'Keeffe
C Susan B. Anthony
D Jane Addams

8

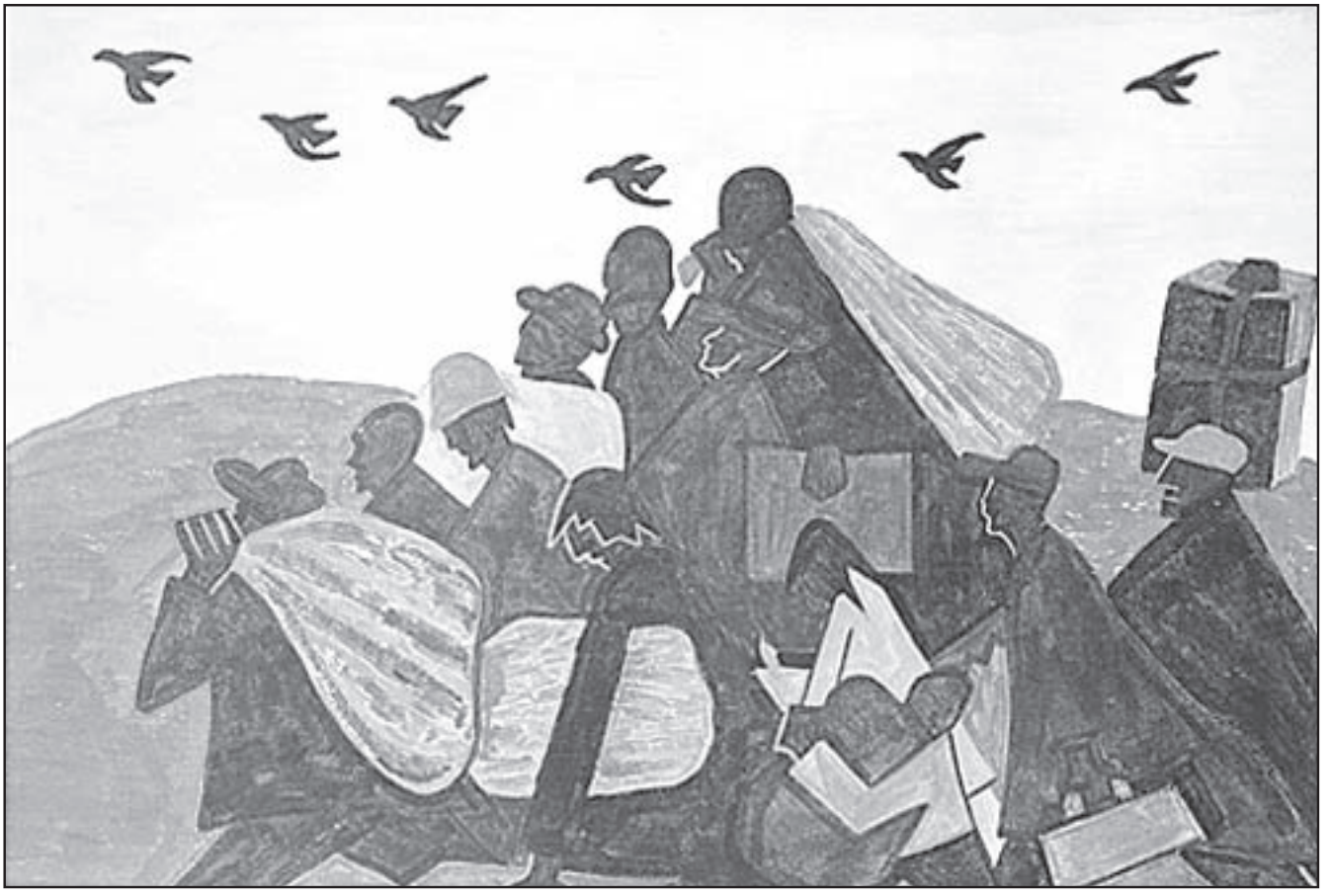

This painting by Jacob Lawrence shows people during the —

F Spanish American War
G Harlem Renaissance
H Great Depression
J Great Migration

9 One result of the Spanish American War was that the United States —

A gained control of Mexico
B became a world power
C adopted a containment policy
D became allied with Russia

10

- Louis Armstrong
- Aaron Copland
- George Gershwin
- Bessie Smith

The people listed in this box were —

F poets
G writers
H painters
J musicians

11 Which of the following was a result of Prohibition in the 1920s?

A More jobs on farms
B Fall of the stock market
C Growth of organized crime
D Less unemployment in cities

12

African-American Population in Selected States

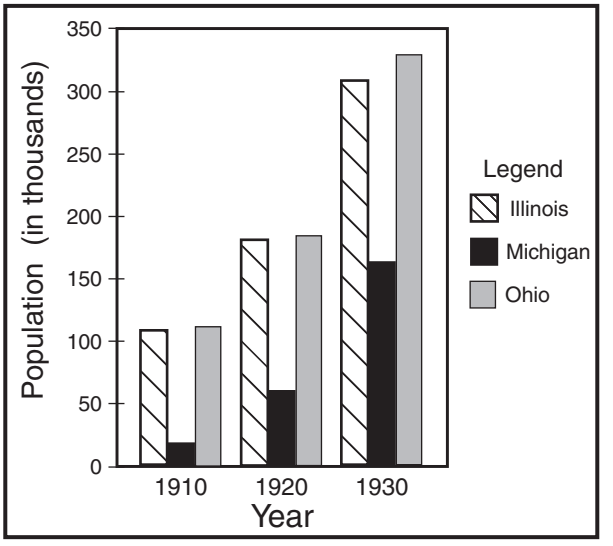

Why did African Americans move from the South to these states between 1910 and 1930?

F The climate was better.

G There were fewer taxes.

H The housing was free.

J There were more jobs.

13 One reason the United States became involved in World War I was because of its close political and economic ties to —

A Austria-Hungary

B India

C Great Britain

D Russia

14 During World War II, Germany declared war on the United States just after the United States had —

F left the war in France

G invaded North Africa

H attacked Great Britain

J gone to war with Japan

15 During the 1930s, American foreign policy emphasized neutrality, but this position changed when the United States began —

A firing on German warships

B sending soldiers to Europe

C supplying weapons to Japan

D giving economic aid to the Allies

16

World War II in the Pacific

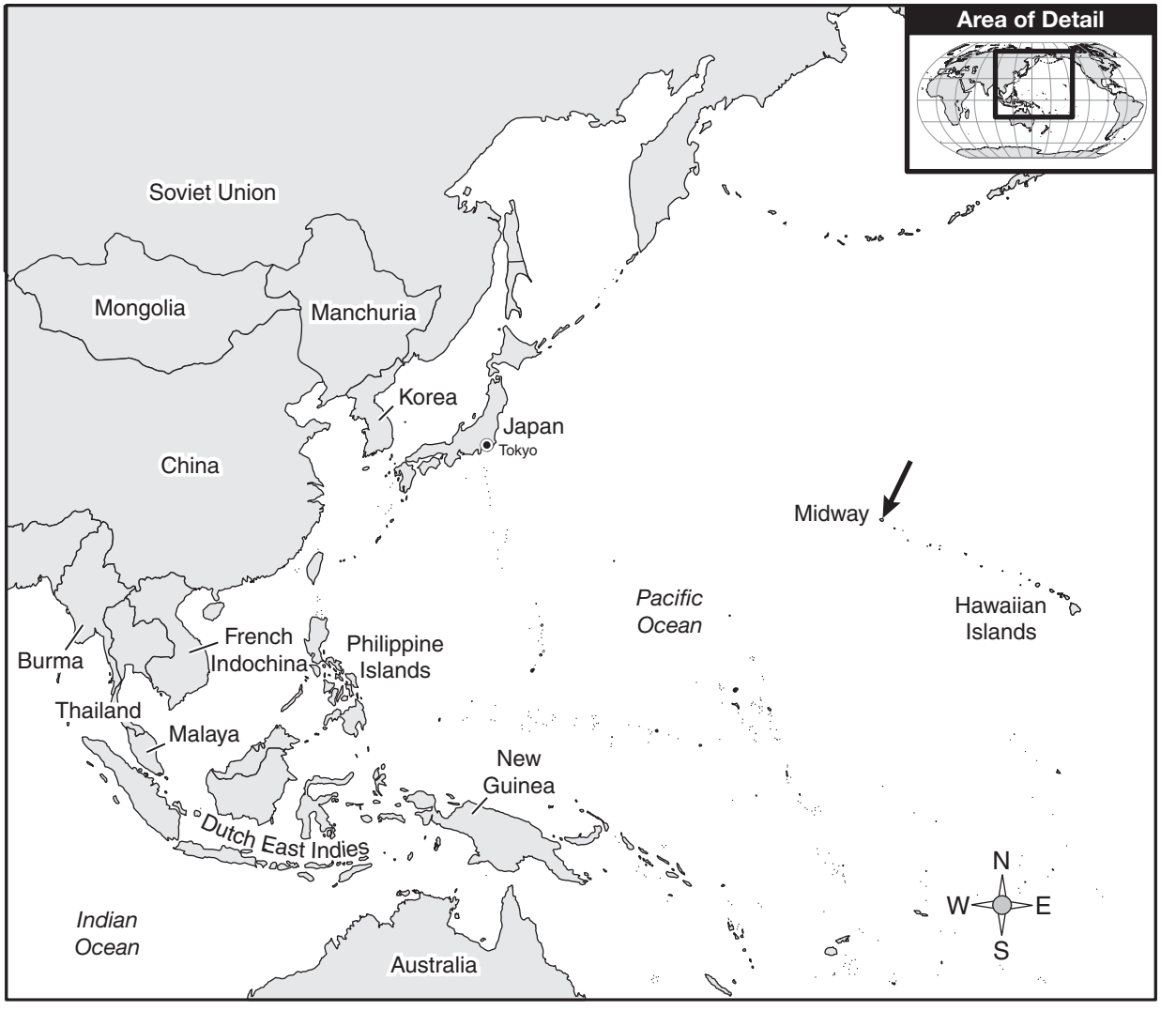

This arrow is pointing to an island that was important in World War II because it was where —

F the United States defeated the Japanese navy

G the Soviet Union lost several submarines

H Germany invaded the Hawaiian Islands

J Japan halted the United States advance

GO ON

17

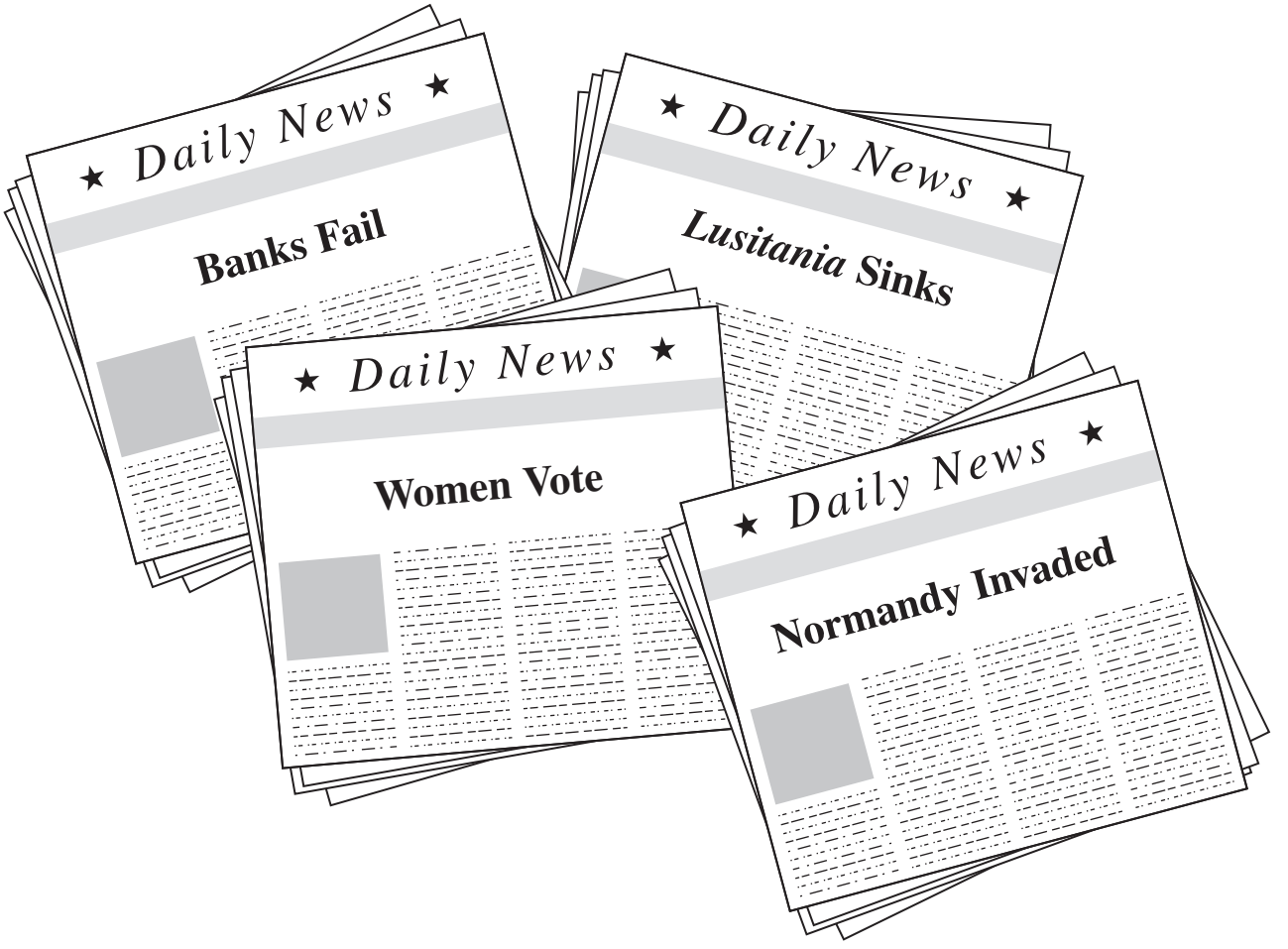

Which of these headlines would *most* likely have appeared during World War II?

A Banks Fail

B Women Vote

C *Lusitania* Sinks

D Normandy Invaded

18 During World War II, Americans supported the war effort by —

F conserving resources
G protecting large cities
H buying more food products
J building houses for returning soldiers

19

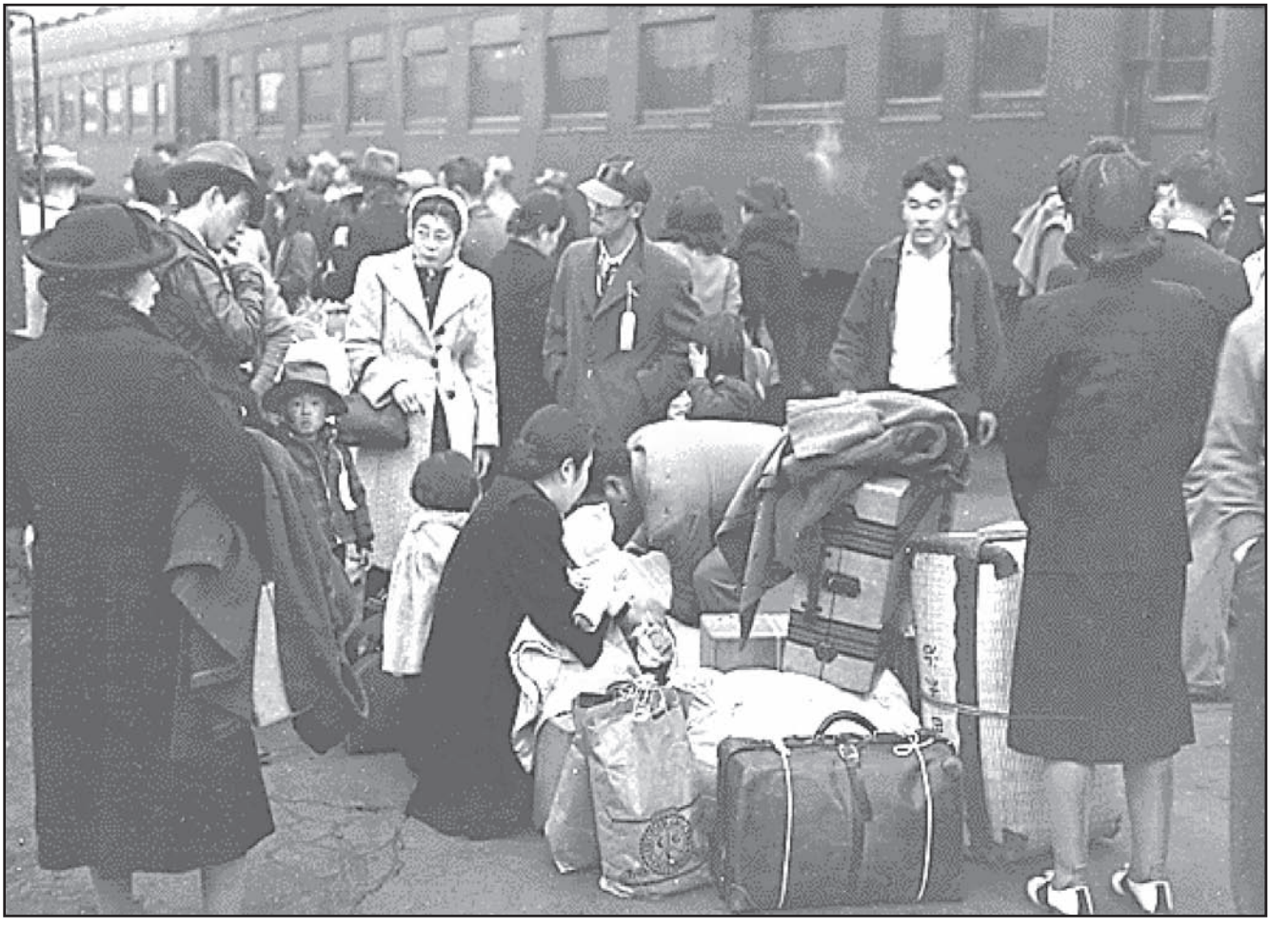

During World War II, the people in this photograph were relocated to internment camps by the United States government because of —

A age

B citizenship status

C race

D economic need

20 Which post-World War II conflict ended with neither side winning?

F North Korea against South Korea
G The United States against Panama
H East Berlin against West Berlin
J Hungary against the Soviet Union

21 After World War II, which country gave large amounts of financial aid to rebuild European countries?

A Soviet Union
B United States
C France
D Italy

22

Berlin Wall

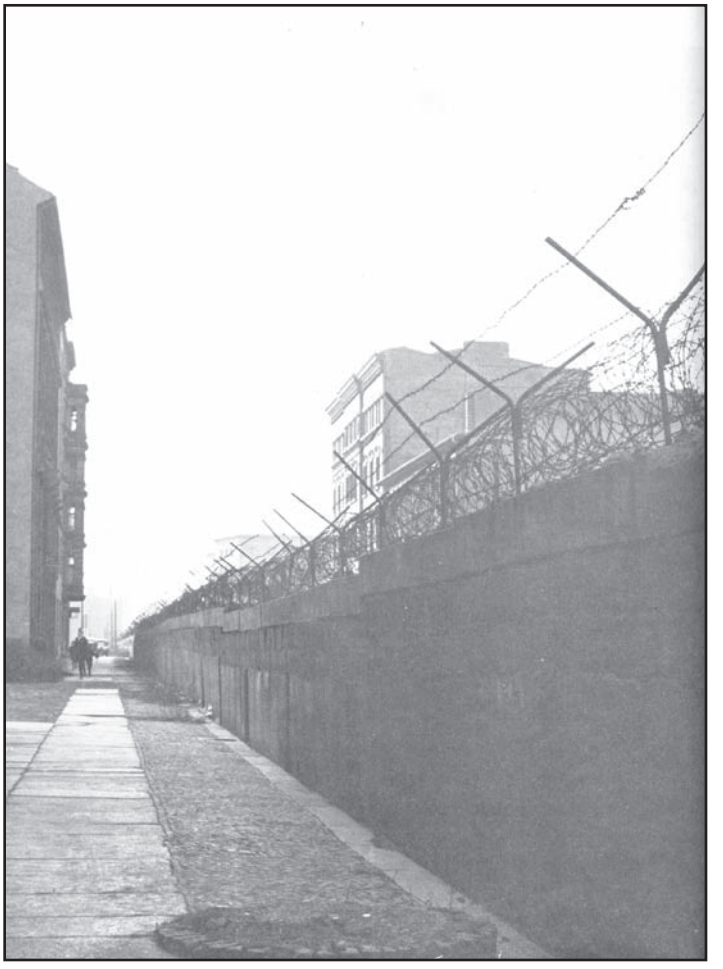

This picture would *most* likely be found in a book titled —

F *Responses to Environmental Challenges*

G *Post-World War II Europe*

H *Industrialization of the European Economy*

J *How Technology Changed Modern Warfare*

23

- Education and training
- Loan guaranty for a home, farm, or business
- Unemployment pay of $20 a week for up to 52 weeks
- Job-finding assistance

The *best* title for this list is —

A GI Bill of Rights
B Social Security
C Selective Service
D Civil Rights Act

24 The United Nations was established in 1945 in order to —

F prevent future wars
G punish the Axis Powers
H oppose atomic weapons
J limit Soviet influence

25 How did the Baby Boom change life in the United States?

A Child labor increased.
B Fewer new homes were built.
C More people moved to large cities.
D The population grew quickly.

26

The Americas, 1962

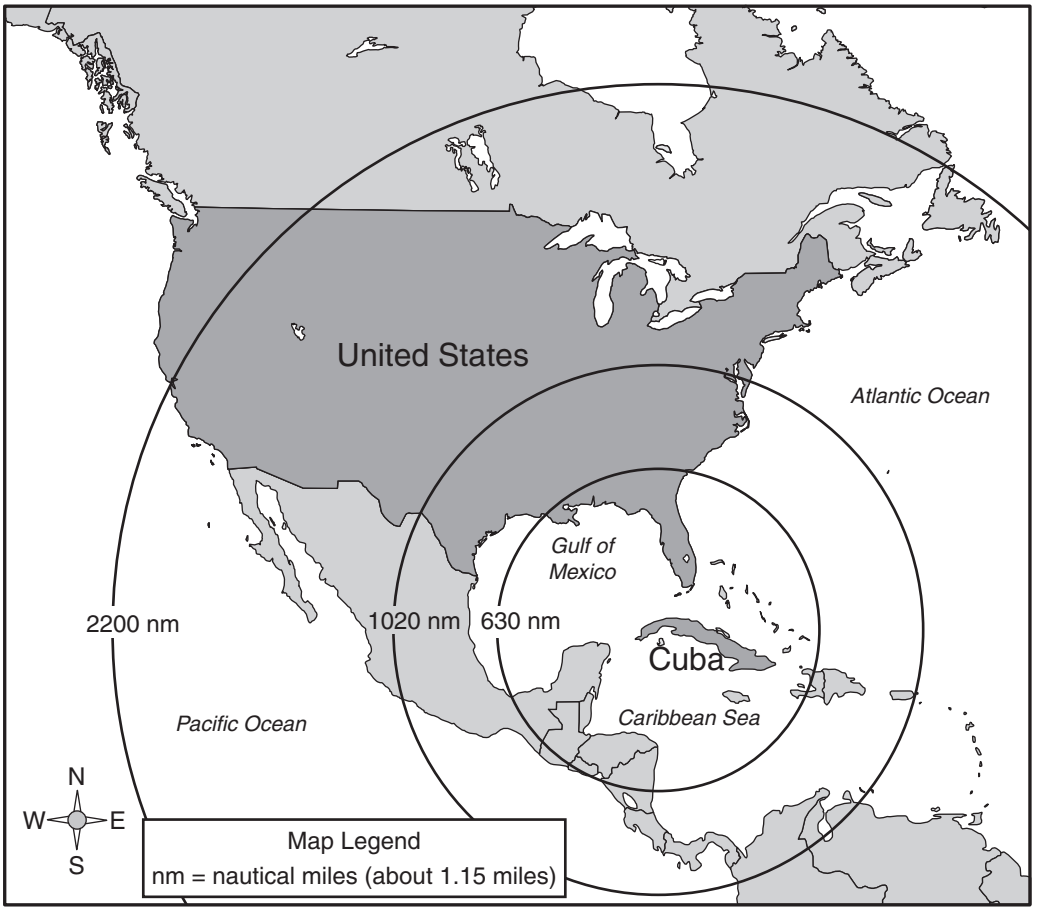

What do the circular lines on this Cold War map from the Kennedy presidency *most* likely represent?

F The distance planes could fly without refueling
G The impact of earthquakes on the region
H The weather patterns in the area
J The reach of nuclear missiles

27

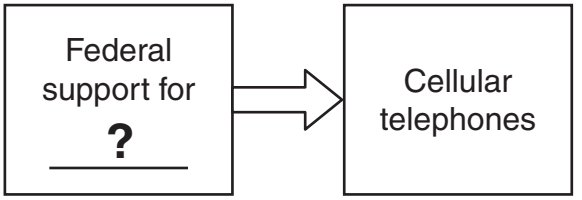

Which phrase completes this diagram?

A banking services
B transportation systems
C satellite systems
D education programs

28 One *major* effect of telecommunication technology is that it has —

F slowed improvements in transportation
G improved the possibilities for peace
H increased access to information
J reduced the need for education

29 Which of the following inventions had the *greatest* impact on westward expansion?

A

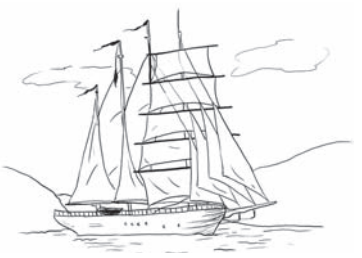

B

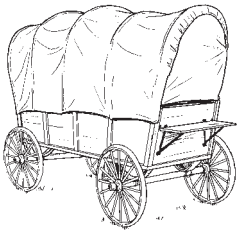

C

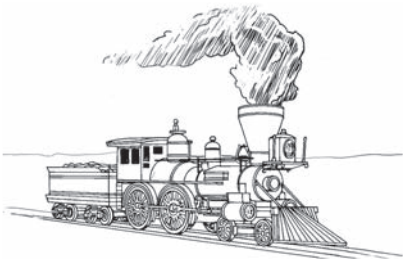

D

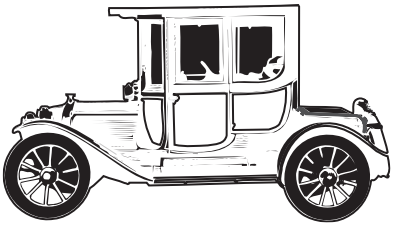

30

Northeastern Cities

- New York
- Boston
- Philadelphia
- ____?____

Which city completes the list?

F Pittsburgh
G Los Angeles
H Atlanta
J St. Louis

31

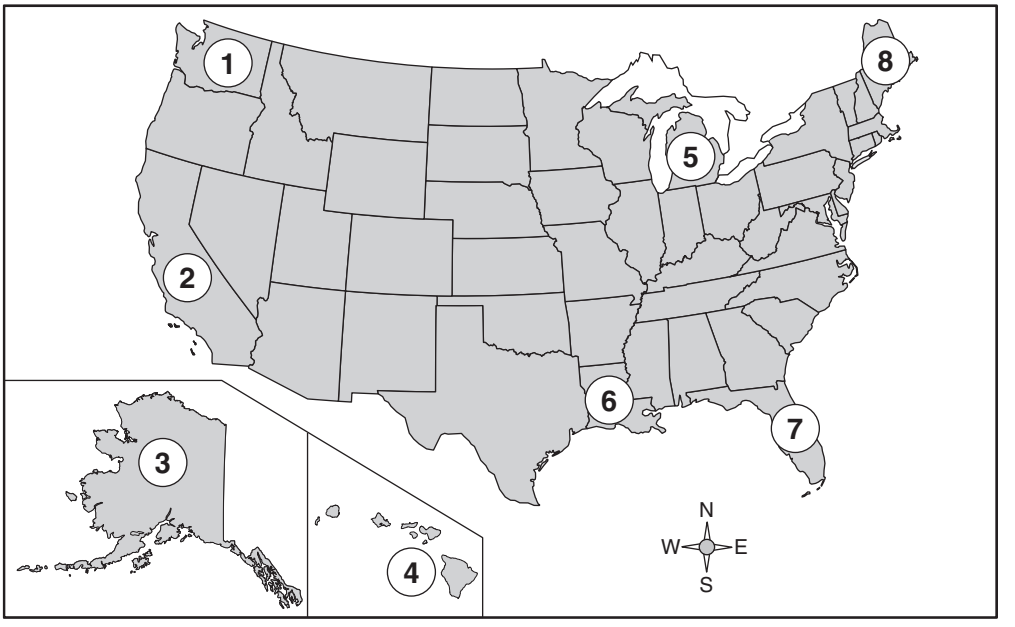

The United States

Which two numbers on this map identify noncontiguous states?

A 1 and 2
B 3 and 4
C 5 and 6
D 7 and 8

GO ON

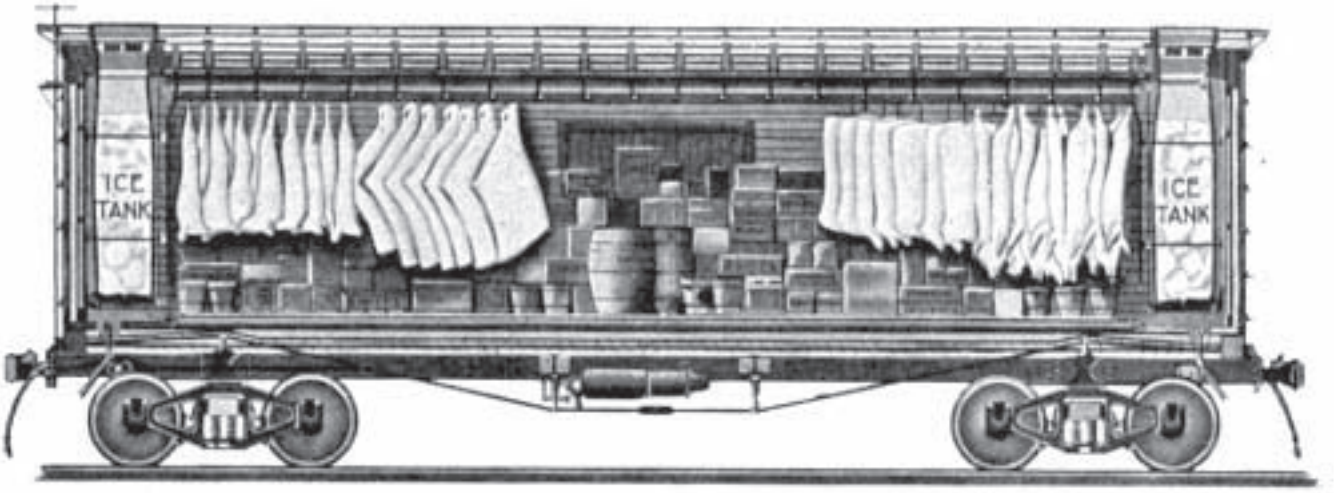

32

Refrigerator Car

This advancement in transportation would *most* likely have resulted in more —

F worker safety
G wheat production
H national markets
J government spending

GO ON

33

Regions of the Continental United States

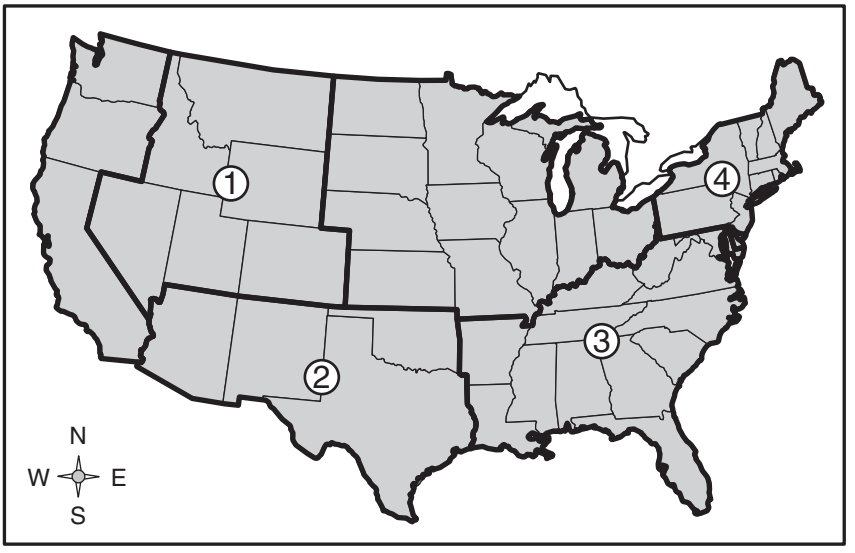

In which numbered region is Santa Fe located?

A 1
B 2
C 3
D 4

GO ON

34 All of the following helped change the United States from an agricultural to an industrial nation EXCEPT —

F new inventions
G free land
H labor force
J raw materials

35

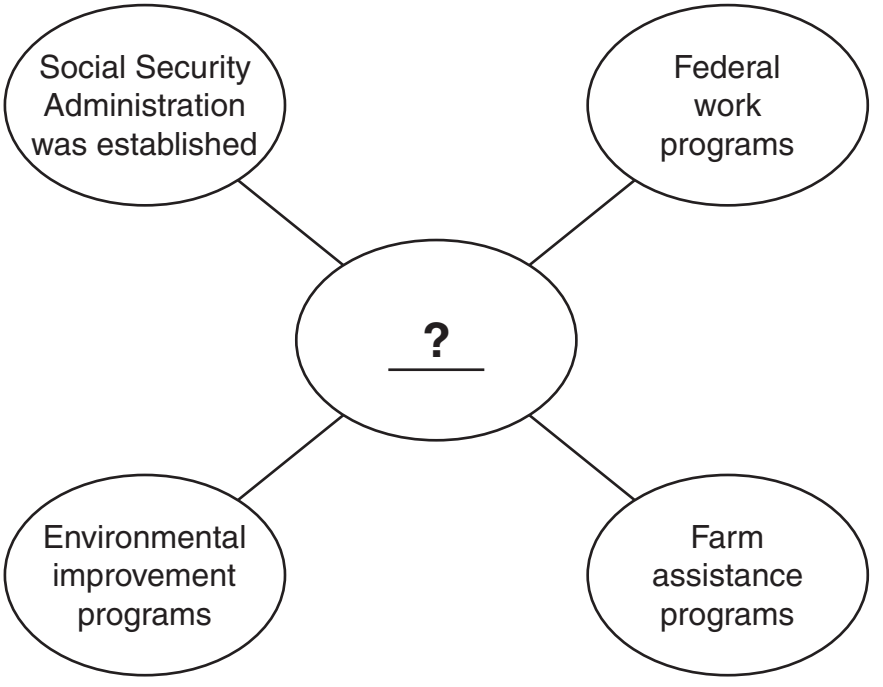

Which of the following completes this diagram?

A The Fair Deal
B The Great Society
C The New Frontier
D The New Deal

GO ON

36 Which of these did *not* occur after World War II?

F Consumer goods were rationed.
G Americans bought products on credit.
H Labor unions merged.
J The technology industry boomed.

37 In 1961, the Freedom Riders rode buses to —

A demonstrate in support of equal rights for women
B protest the expansion of American involvement in Vietnam
C expose illegal segregation practices in the South
D raise environmental awareness of automobile pollution

38 In *Brown v. Board of Education*, the United States Supreme Court held that —

F public schools could be segregated
G separate but equal schools were not acceptable
H all children should attend school
J schools should be given equal amounts of money

39 In which industry did Guglielmo Marconi and David Sarnoff work?

A Communications
B Steel
C Transportation
D Textiles

40

> This great nation will endure as it has endured . . . . So, first of all, let me . . . [state] my firm belief that the only thing we have to fear is fear itself . . . .
>
> —President Franklin D. Roosevelt, March 3, 1933

President Franklin D. Roosevelt was telling the American people that —

F help was coming from the business community
G the country should worry about a revolution
H World War II would soon be over
J the country could survive the Great Depression

STOP

Answer Key-CSH036-H0117

Test Sequence Number	Correct Answer	Reporting Category	Reporting Category Description
1	D	001	Emergence of Modern America: 1877 to Early 1900s
2	G	001	Emergence of Modern America: 1877 to Early 1900s
3	A	001	Emergence of Modern America: 1877 to Early 1900s
4	G	001	Emergence of Modern America: 1877 to Early 1900s
5	C	001	Emergence of Modern America: 1877 to Early 1900s
6	F	001	Emergence of Modern America: 1877 to Early 1900s
7	D	001	Emergence of Modern America: 1877 to Early 1900s
8	J	002	Turmoil and Change: 1890s to 1945
9	B	002	Turmoil and Change: 1890s to 1945
10	J	002	Turmoil and Change: 1890s to 1945
11	C	002	Turmoil and Change: 1890s to 1945
12	J	002	Turmoil and Change: 1890s to 1945
13	C	002	Turmoil and Change: 1890s to 1945
14	J	002	Turmoil and Change: 1890s to 1945
15	D	002	Turmoil and Change: 1890s to 1945
16	F	002	Turmoil and Change: 1890s to 1945
17	D	002	Turmoil and Change: 1890s to 1945
18	F	002	Turmoil and Change: 1890s to 1945
19	C	002	Turmoil and Change: 1890s to 1945
20	F	003	United States since World War II
21	B	003	United States since World War II
22	G	003	United States since World War II
23	A	003	United States since World War II
24	F	003	United States since World War II
25	D	003	United States since World War II
26	J	003	United States since World War II
27	C	003	United States since World War II
28	H	003	United States since World War II
29	C	004	Geography
30	F	004	Geography
31	B	004	Geography
32	H	004	Geography
33	B	004	Geography
34	G	005	Civics and Economics
35	D	005	Civics and Economics
36	F	005	Civics and Economics
37	C	005	Civics and Economics
38	G	005	Civics and Economics
39	A	005	Civics and Economics
40	J	005	Civics and Economics

US History II, Core 1

If you get this many items correct:		Then your converted scale score is:
0		000
1		135
2		181
3		209
4		230
5		247
6		261
7		273
8		284
9		294
10		304
11		313
12		321
13		329
14		337
15		344
16		352
17		359
18		366
19		373
20		380
21		387
22		394
23		**401**
24		408
25		416
26		423
27		431
28		439
29		447
30		456
31		466
32		476
33		487
34		499
35		**513**
36		530
37		550
38		578
39		600
40		600