VIRGINIA STANDARDS OF LEARNING

Spring 2007 Released Test

END OF COURSE WORLD HISTORY II

Form H0117, CORE 1

Property of the Virginia Department of Education

©2007 by the Commonwealth of Virginia, Department of Education, P.O. Box 2120, Richmond, Virginia 23218-2120. All rights reserved. Except as permitted by law, this material may not be reproduced or used in any form or by any means, electronic or mechanical, including photocopying or recording, or by any information storage or retrieval system, without written permission from the copyright owner. Commonwealth of Virginia public school educators may reproduce any portion of these released tests for non-commercial educational purposes without requesting permission. All others should direct their written requests to the Virginia Department of Education, Division of Student Assessment and School Improvement, at the above address or by e-mail to Student_Assessment@doe.virginia.gov.

Directions

Read each question and choose the best answer. Then mark the space on your answer document for the answer you have chosen.

SAMPLE

How were the United States and the Soviet Union described after World War II?

A Allies
B Democracies
C Superpowers
D Imperialists

1 Shortly after the initial contact with Europeans, American Indian (First American) populations began to decrease rapidly because of —

A warfare
B famine
C disease
D genocide

2 The spread of Martin Luther's views led to the establishment of —

F Judaism
G Catholicism
H Mormonism
J Protestantism

3

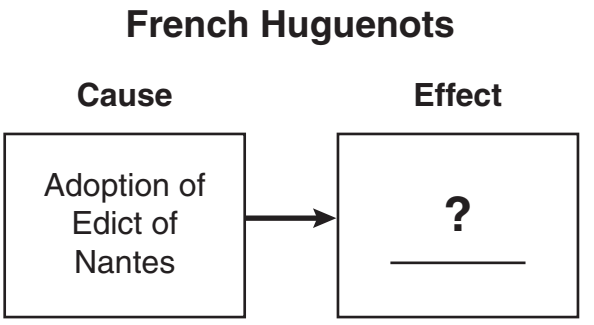

Which of the following *best* completes this diagram?

A Freedom of press
B Freedom of religion
C Freedom of speech
D Freedom of petition

4 The Columbian Exchange introduced which of the following to Europeans?

F Corn
G Cows
H Wheat
J Horses

5

European Cities With Printing Presses 1470–1500

Year	Number of Cities
1470	14
1480	104
1490	167
1500	213

Which of the following *most* likely resulted from the change shown in this table?

A Higher literacy rates
B Decline in secularism
C Stronger monarchies
D End of the guild system

6 From the mid-1600s to the mid-1800s, Japan controlled foreign influences on its society by using —

F mercantilism
G nationalism
H isolationism
J feudalism

7

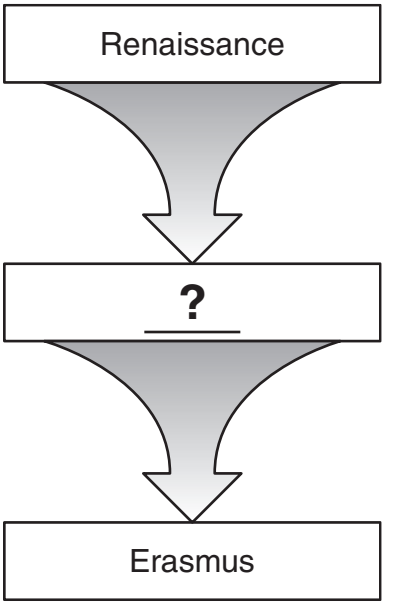

Which of the following *best* completes this diagram?

A Humanism
B Socialism
C Nationalism
D Protestantism

GO ON

Spread of the Mughal Empire

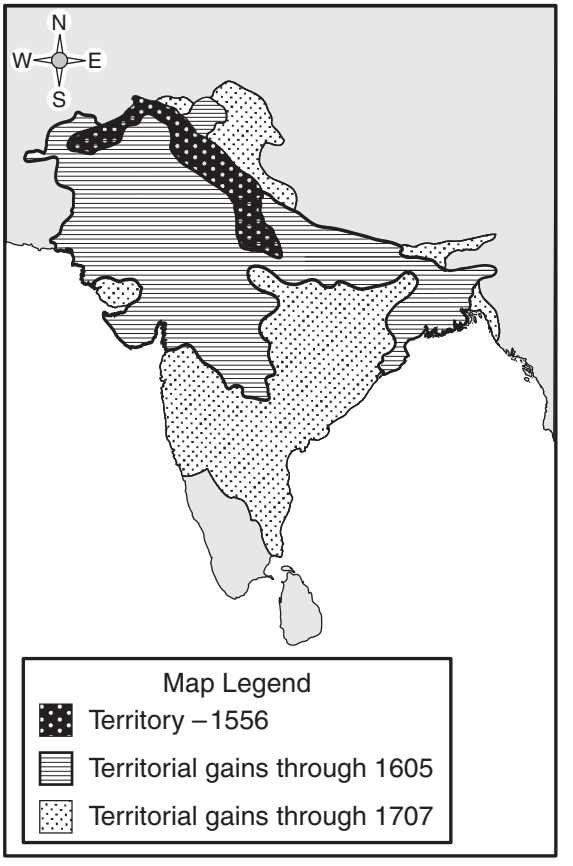

The Mughal Empire originated in the area now known as —

F Northern India
G Southern China
H the Middle East
J the Balkan Peninsula

9

Planetary Orbits Around the Sun

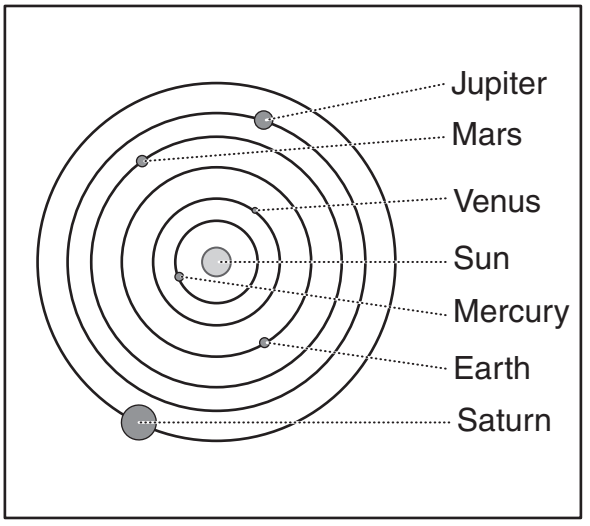

Whose scientific theory is illustrated by this picture?

A Louis Pasteur
B Nicolaus Copernicus
C William Harvey
D Isaac Newton

10 Toussaint L'Ouverture led a successful revolution against French rule in —

F Algeria
G Haiti
H Brazil
J Mexico

11

> The end of law is, not to abolish or restrain, but to preserve and enlarge freedom.
>
> — John Locke, *Second Treatise of Civil Government,* 1690

Locke influenced the French Revolution when he argued against —

A social reforms
B political parties
C absolute monarchy
D parliamentary power

12

Symbols of Absolutist Power

Country	Monarch	Symbol of Power
Russia	Peter the Great	St. Petersburg
France	Louis XIV	?

Which completes the table?

F Louvre Palace
G Palace at Versailles
H Bastille Prison
J Cathedral of Notre Dame

13 A new form of literature called the novel was developed during the —

A Enlightenment
B Scientific Revolution
C Reformation
D Age of Exploration

14 The American Revolution influenced independence movements in South America by —

F offering military aid to support revolts
G providing an example of a successful colonial rebellion
H blockading Spanish military and trade ships
J undermining English military and economic power

15

> Germany does not look to Prussia's liberalism, but to her power . . . The great questions of the day are not to be decided by speeches and majority resolutions . . . but by blood and iron!
>
> — Otto von Bismarck, 1861

What term is used to describe Bismarck's beliefs expressed in this quote?

A Realpolitik
B Perestroika
C Imperialism
D Appeasement

16 During the 19th century, one reason European nations were interested in controlling the Suez Canal was that the canal —

F linked ports in China and Japan to India
G enabled the discovery of silks and spices in South America
H established a direct sea trade route from Europe to east Asia
J allowed for European access to India around the southern tip of Africa

17 Giuseppe Garibaldi played a *major* role in the —

A forming of the Kingdom of Sardinia
B unification of Italy
C strengthening of the powers of the Pope
D destruction of the Italian republican movement

18

China

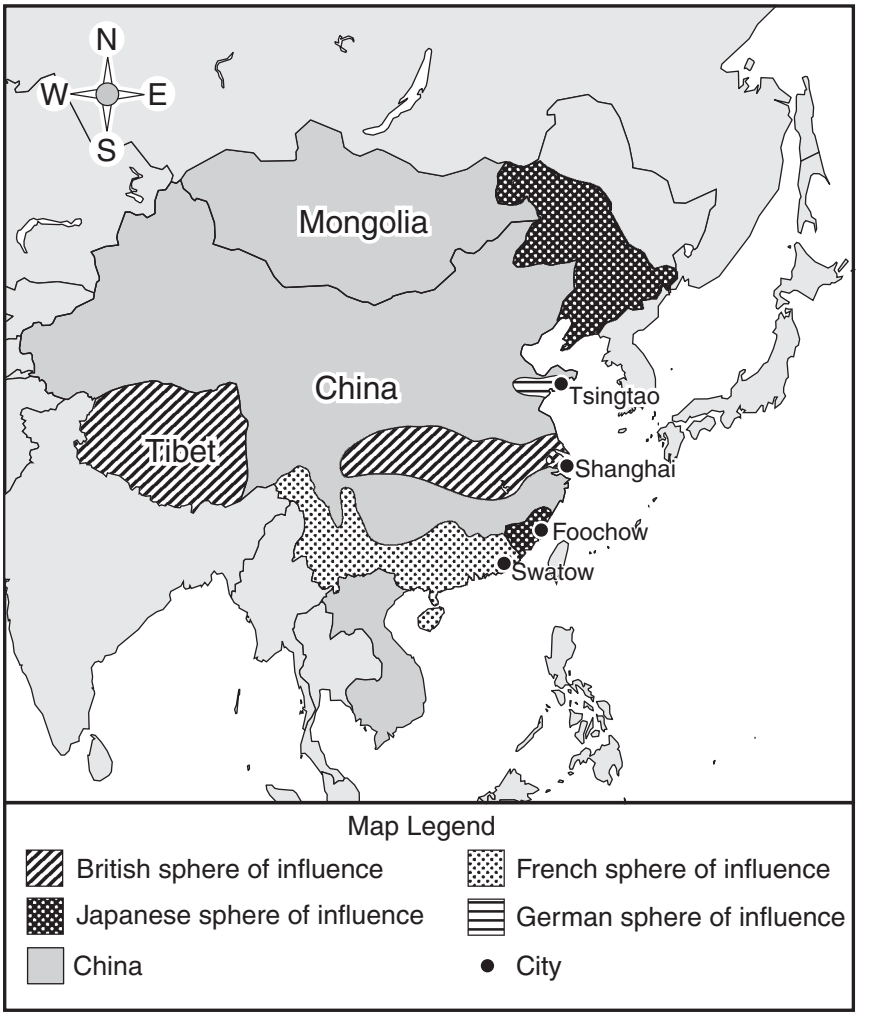

Which city was in German-controlled territory?

F Swatow
G Foochow
H Shanghai
J Tsingtao

GO ON

19 What was one factor that increased demands for colonial independence after World War I?

A Breakup of the British Empire

B Discovery of oil in the colonies

C Participation of colonies in the war

D Cost of German war reparations

20

Northern Hemisphere

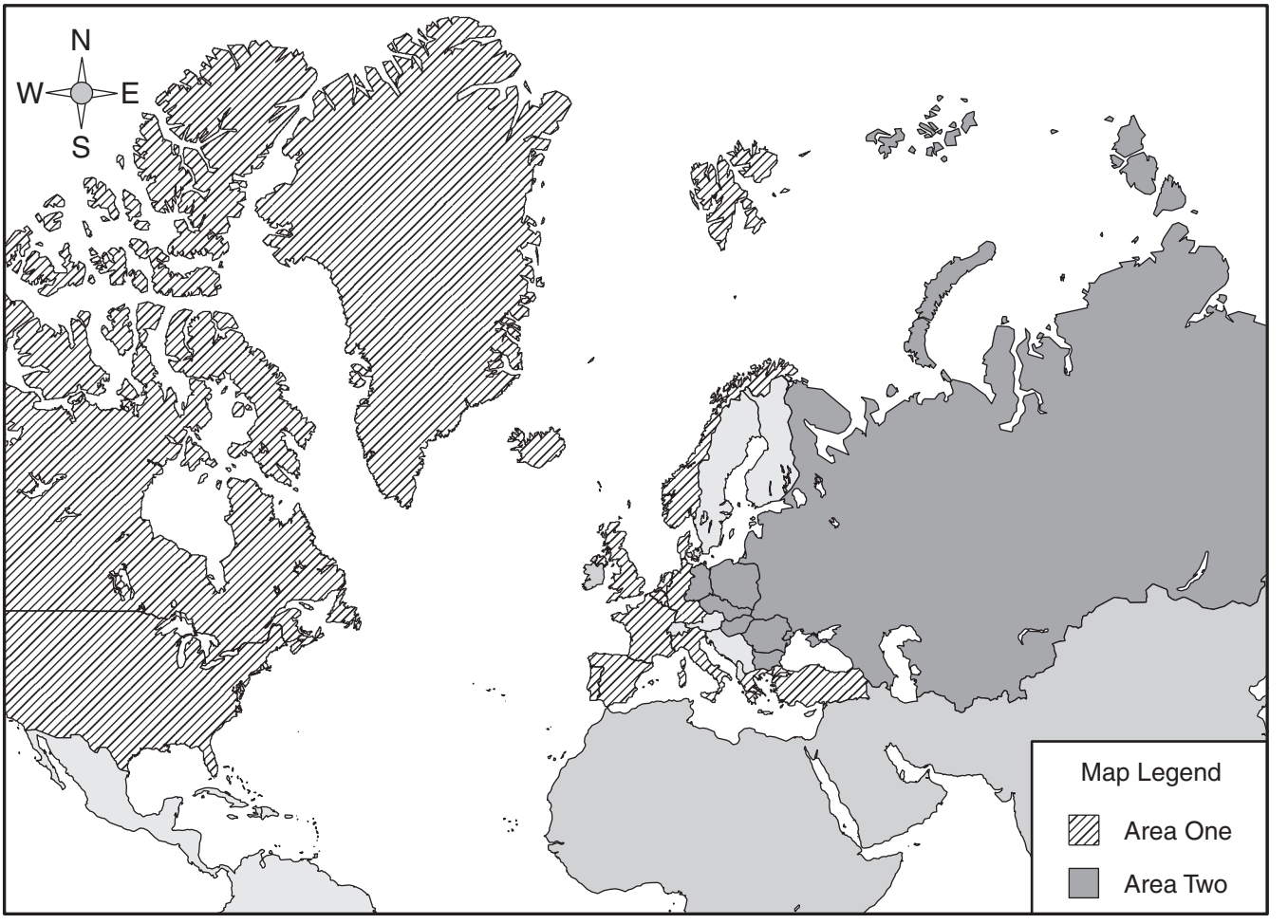

What is represented by the two areas marked on this map?

F The Allies and the Axis

G The Protestants and the Catholics

H The North Atlantic Treaty Organization and the Warsaw Pact

J The World Trade Organization and the International Monetary Fund

21 One reason the United States ended its policy of isolation and entered World War I was the —

A fall of the Ottoman Empire
B Japanese invasion and conquest of Manchuria
C truce between revolutionary Russia and Germany
D discovery of German attempts to ally with Mexico

22 Vladimir Lenin's New Economic Policy differed from Joseph Stalin's Five-Year Plan because the New Economic Policy —

F allowed some privately-owned businesses
G increased regulation of production
H eliminated collective farming
J imposed production mandates

23

Causes	Result
• No power to enforce its decisions • United States did not participate	Failure

What body does this table describe?

A International Monetary Fund
B World Trade Organization
C Congress of Vienna
D League of Nations

24

World War I Events

1. Great Britain declares war on Germany.
2. The United States declares war on Germany.
3. Austrian Archduke Franz Ferdinand is assassinated.
4. Russia withdraws from the war.

In which order did these events occur?

F 1, 2, 4, 3
G 2, 4, 3, 1
H 3, 1, 2, 4
J 4, 3, 1, 2

25 During the decades before World War II, industrialization in Japan led to a growing demand for —

A democracy
B immigrant labor
C natural resources
D universities

26

> . . . wage war, by sea, land and air, with all our strength, that God can give us . . . against monstrous tyranny.

Which World War II leader encouraged the British people to resist the Nazis with these words?

F Franklin D. Roosevelt
G Joseph Stalin
H Dwight D. Eisenhower
J Winston Churchill

27 The Soviet Union entered World War II —

A after the defeat of the Bolshevik party
B in response to German invasion
C after the D-Day invasion of Normandy
D in response to United States involvement

28

- Russia's defeat in the Russo-Japanese War
- High Russian casualties in World War I
- Incompetent leadership by Tsar Nicholas II
- Peasants' demands for land reform

What is the *best* title for this list?

F Causes of the Russian Revolution of 1917

G Failures of the League of Nations

H Reasons for the Nazi Party's Rise to Power

J Weakness of Russia on the Eve of World War II

29

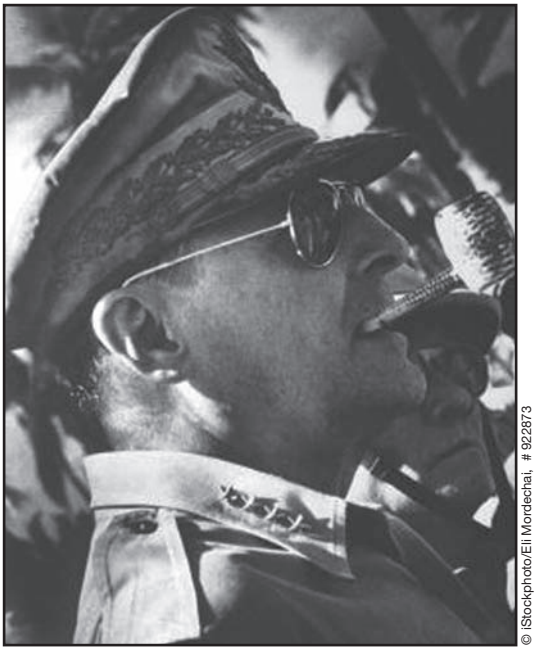

© iStockphoto/Eli Mordechai, # 922873

Who was this commander of the Pacific during World War II and administrator of Japan after the war?

A Douglas MacArthur

B George S. Patton

C Dwight D. Eisenhower

D George Marshall

30

> A Jew cannot be a Reich citizen. He has no voting rights in political matters; he cannot occupy public office.
>
> — First [Implementing] Decree to the German Reich Citizenship Law, November 14, 1935

This law is an example of policies that eventually led to the —

F invasion of the Soviet Union

G invasion of Poland

H Great Purge

J Holocaust

31

Zones of Occupation

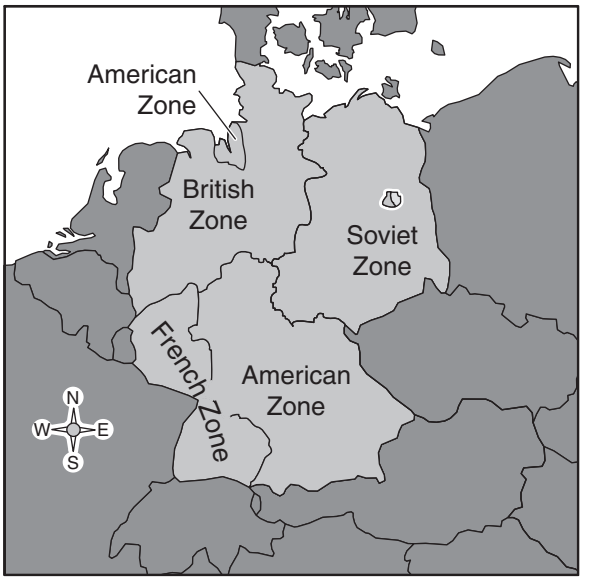

The occupied areas shown in this map became the countries of —

A Bosnia and Serbia

B Albania and Yugoslavia

C East Pakistan and West Pakistan

D East Germany and West Germany

32

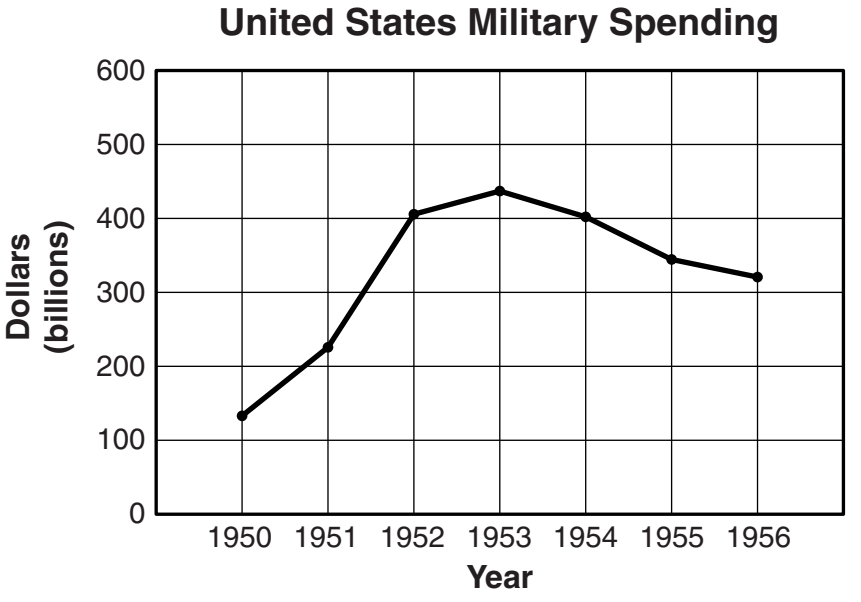

Which of the following explains the rise in military spending on the graph?

F World War I
G World War II
H The Korean War
J The Persian Gulf War

33 The ideological basis of the Cold War was conflict between communism and —

A monarchy
B socialism
C democracy
D fascism

GO ON

34 Which of the following was true before Syria became independent?

F Syria was ruled under the mandate system.
G Syria was a part of the Russian Empire.
H Large oil reserves were discovered in Syria.
J The Treaty of Versailles was enforced in Syria.

35 Which leader was *most* closely associated with stopping the spread of communism?

A Jomo Kenyatta
B Mohandas Gandhi
C Harry Truman
D Kaiser Wilhelm II

36 Which headline resulted from the United States policy of containment?

F

NEWS

United States Escalates Military Involvement in Vietnam

G

NEWS

Allied Forces Drive Nazis From Beaches of Normandy

H

NEWS

United States Forces Attack Panama

J

NEWS

Hiroshima Devastated by Atomic Bomb

37 During the decades *immediately* after World War II, East Germany, Czechoslovakia, and Poland were —

A democracies with free market economies

B dominated by the Soviet Union

C provinces of Austria-Hungary

D divided into smaller independent states

38

- Supported nationalist movements to demand independence from colonial rule
- Jailed by the British for presumed connections to Mau Mau violence
- Negotiated with the British to enact his country's independence
- After independence, served as prime minister and then president

Which African political leader is described by this list?

F Kwame Nkrumah

G Jomo Kenyatta

H Patrice Lumumba

J Haile Selassie

39 Which method did Mohandas Gandhi advocate to achieve the goal of Indian independence?

A Nonviolent civil disobedience

B Violent public demonstration

C Economic embargo

D Guerrilla warfare

40 The creation of the nation of Pakistan was a result of —

F religious conflicts within India
G a mandate by the United Nations
H economic depression in India
J a revolt against imperialist France

41 Which belief is common to Judaism, Christianity, and Islam?

A Reincarnation
B Animism
C Monotheism
D Karma

42 The mandate system was established by the —

F Soviet Union
G Warsaw Pact
H Ottoman Empire
J League of Nations

43 The Torah is to Judaism as which of the following is to Islam?

A Mecca
B Kaaba
C Muhammad
D Koran (Qur'an)

44

- The caste system
- Reincarnation
- Karma

The table lists characteristics of —

F Islam
G Hinduism
H Judaism
J Buddhism

45

1500

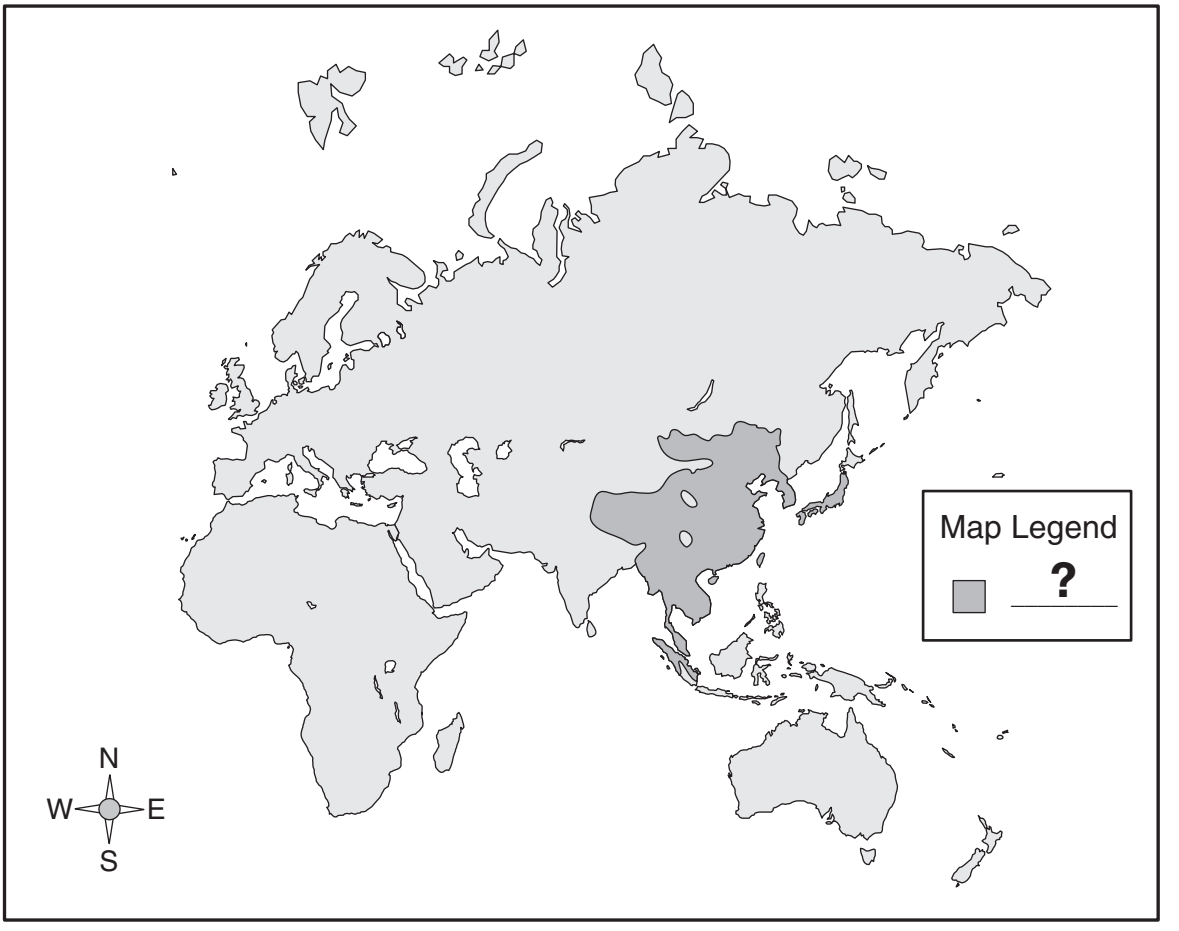

Which religion *best* completes the map legend?

A Islam
B Hinduism
C Buddhism
D Christianity

GO ON

46 Which 16th-century empire was located in South America?

F Incan
G Aztec
H Mayan
J Songhai

47 The trans-Saharan trade route of the 16th century was important to the exchange of products and the spread of —

A Judaism
B Buddhism
C Christianity
D Islam

48 The Persian Empire ruled the territory of which modern nation?

F Spain
G Iran
H Algeria
J China

49

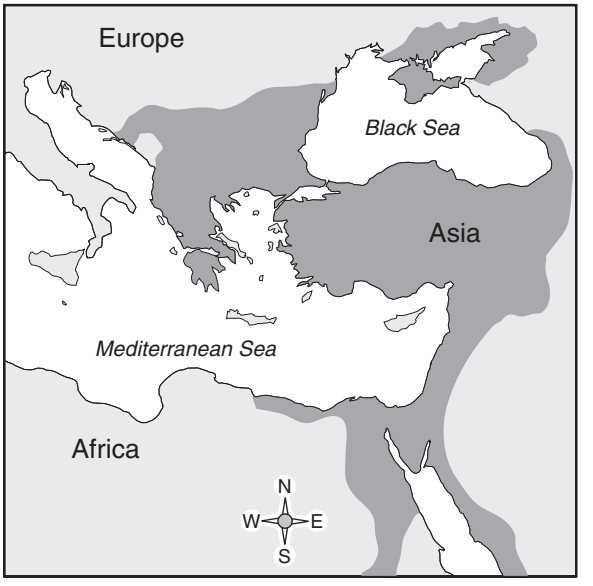

In the 1500s, the darker shaded region on the map was ruled by the —

A Russian Empire
B Spanish Empire
C Hapsburg Empire
D Ottoman Empire

50 In 1500, which of these religions was widespread in Europe?

F Islam
G Hinduism
H Buddhism
J Christianity

51

Long-Distance Trade in the 1500s

Exports From the Americas	Imports to the Americas
• Gold • Sugar • Tobacco • Furs	• Slaves • Iron • Furniture • Books

This table describes the triangular trade between Europe, the Americas, and —

A East Asia
B West Africa
C Eastern Europe
D Southwest Asia

52 During the Congress of Vienna, what was the goal of the "balance of power" doctrine?

F Granting equal voting rights to all citizens
G Dividing authority between kings and parliaments
H Preventing one nation from becoming more powerful than others
J Sharing power between nations and religious institutions

53 Which of Napoleon's achievements influences governments today?

A The conquest of Portugal
B The unification of Europe
C The codification of the law
D The restoration of the monarchy

54 What was one result of the British Enclosure Movement?

F There were fewer factory owners.
G More foreigners bought farmland.
H There was less production of coal.
J More people moved to the cities.

55 How did the Industrial Revolution improve the standard of living in England?

A By giving government more power to regulate business
B By protecting industries from foreign competition
C By increasing the production of affordable goods
D By discovering new sources of raw materials

56 Improving economic status for workers through collective bargaining was the *primary* reason for the formation of —

F associations of journeymen
G craft guilds
H secret fraternal organizations
J labor unions

57 Several modern-day conflicts in the Middle East have involved Jews and —

A Christians
B Hindus
C Muslims
D Buddhists

58

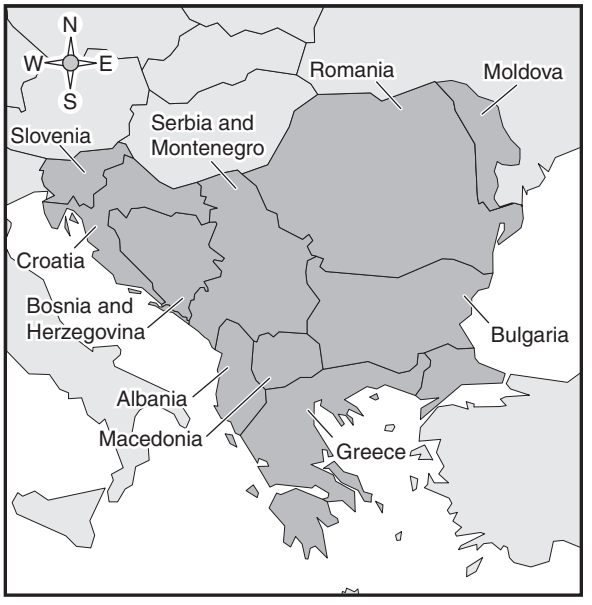

Peninsula

Which peninsula is identified by the darker-shaded area on this map?

F Italian
G Balkan
H Iberian
J Scandinavian

59 The North American Free Trade Agreement (NAFTA) increased the economic interdependence of the United States, Mexico, and Canada by —

A limiting tariffs
B reducing environmental dangers
C creating a united judicial system
D establishing common currency

60

Statistics of Selected Nations

Nation	Literacy Rate	Male Life Expectancy (years)	Per Capita GDP	Annual Population Increase
Afghanistan	36%	48	$700	2.35%
Chad	48%	47	$1,100	3.07%
Haiti	53%	50	$1,700	2.07%
Japan	100%	78	$28,000	0.11%

According to the table, which of the following is *most* likely a developed nation?

F Afghanistan
G Chad
H Haiti
J Japan

STOP

Answer Key-EOC025-H0117

Test Sequence Number	Correct Answer	Reporting Category	Reporting Category Description
1	C	001	Emergence of a Global Age
2	J	001	Emergence of a Global Age
3	B	001	Emergence of a Global Age
4	F	001	Emergence of a Global Age
5	A	001	Emergence of a Global Age
6	H	001	Emergence of a Global Age
7	A	001	Emergence of a Global Age
8	F	001	Emergence of a Global Age
9	B	002	Age of Revolutions
10	G	002	Age of Revolutions
11	C	002	Age of Revolutions
12	G	002	Age of Revolutions
13	A	002	Age of Revolutions
14	G	002	Age of Revolutions
15	A	002	Age of Revolutions
16	H	002	Age of Revolutions
17	B	002	Age of Revolutions
18	J	002	Age of Revolutions
19	C	003	Era of Global Wars
20	H	003	Era of Global Wars
21	D	003	Era of Global Wars
22	F	003	Era of Global Wars
23	D	003	Era of Global Wars
24	H	003	Era of Global Wars
25	C	003	Era of Global Wars
26	J	003	Era of Global Wars
27	B	003	Era of Global Wars
28	F	003	Era of Global Wars
29	A	003	Era of Global Wars
30	J	003	Era of Global Wars
31	D	003	Era of Global Wars
32	H	004	Post World War II Period
33	C	004	Post World War II Period
34	F	004	Post World War II Period
35	C	004	Post World War II Period
36	F	004	Post World War II Period
37	B	004	Post World War II Period
38	G	004	Post World War II Period
39	A	004	Post World War II Period
40	F	004	Post World War II Period
41	C	004	Post World War II Period
42	J	004	Post World War II Period
43	D	004	Post World War II Period
44	G	004	Post World War II Period
45	C	005	Geography
46	F	005	Geography
47	D	005	Geography
48	G	005	Geography
49	D	005	Geography
50	J	005	Geography
51	B	006	Civics and Economics
52	H	006	Civics and Economics
53	C	006	Civics and Economics
54	J	006	Civics and Economics
55	C	006	Civics and Economics
56	J	006	Civics and Economics
57	C	006	Civics and Economics
58	G	006	Civics and Economics
59	A	006	Civics and Economics
60	J	006	Civics and Economics

World History II, Core 1

If you get this many items correct:		Then your converted scale score is:
0		000
1		163
2		203
3		227
4		245
5		259
6		271
7		281
8		290
9		299
10		306
11		313
12		320
13		326
14		332
15		338
16		343
17		348
18		353
19		358
20		363
21		368
22		372
23		377
24		381
25		386
26		390
27		394
28		399
29		**403**
30		407
31		411
32		416
33		420
34		424
35		428
36		433
37		437
38		442
39		446
40		451
41		456
42		460
43		465
44		471
45		476
46		481
47		487
48		493
49		**500**
50		507
51		514
52		523
53		532
54		542
55		553
56		567
57		585
58		600
59		600
60		600