GEOGRAPHY

MAP SKILLS

Terms to know

- **Map**: A drawing that shows what places look like from above and where they are located
- **Globe**: A round model of the Earth
- **Symbol**: A picture or thing that stands for something else
- **Map legend**: A list of shapes and symbols used on a map and an explanation of what each stands for
- **Cardinal directions**: The directions of north, east, south, west

Map **symbols** to identify

- **Land**
- **Water**
- **Cities**
- **Roads**

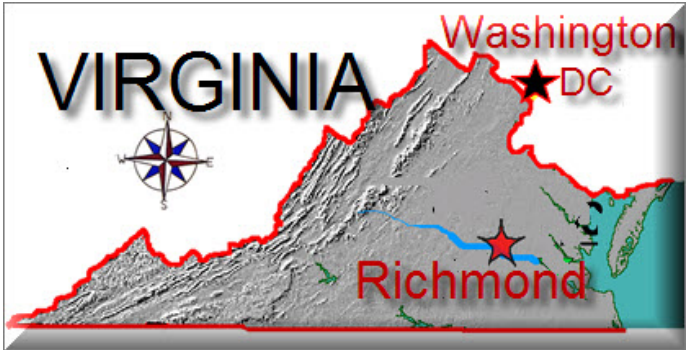

The locations of the capital cities of Washington, D.C., and Richmond, Virginia, are identified by specific symbols (see map below)

Maps include the following:

- **Title**—The name or kind of map
- **Map legend**—A list of shapes and symbols used on a map and an explanation of what each stands for
- **Compass rose**—A symbol that shows direction (north, east, south, and west) on a map

THE GLOBE

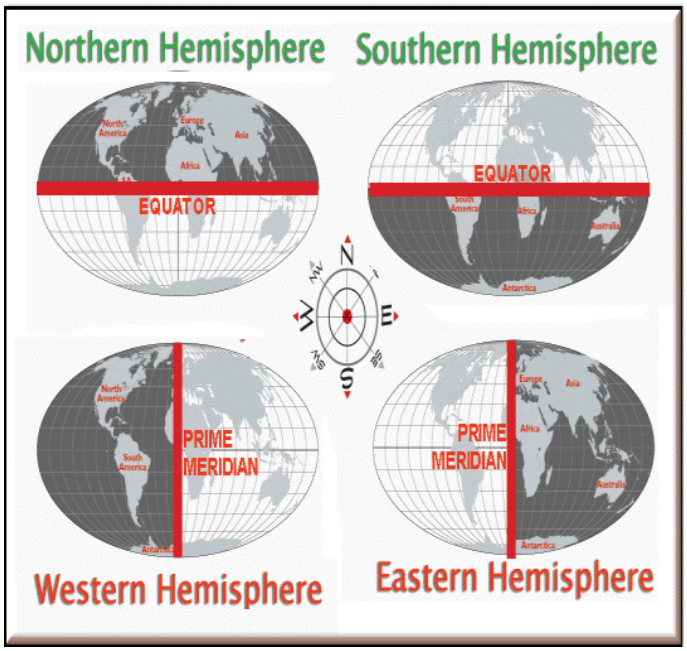

The **equator** and the **prime meridian** divide the globe into **four hemispheres**.

The four hemispheres are **Northern, Southern, Eastern, and Western**.

- **Hemisphere**: Half of a sphere (globe) created by the prime meridian or the equator
- **Equator**: An imaginary line around the middle of the earth that divides the globe into the northern and southern hemispheres
- **Prime meridian:** An imaginary line that divides the globe into the eastern and western hemispheres
- **Regions:** Places that have common characteristics
- **Continent:** A large body of land on the Earth

Students should know where the United States is located...

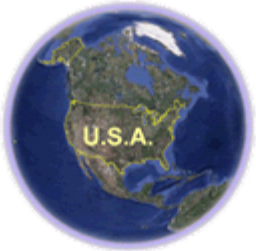

on the globe

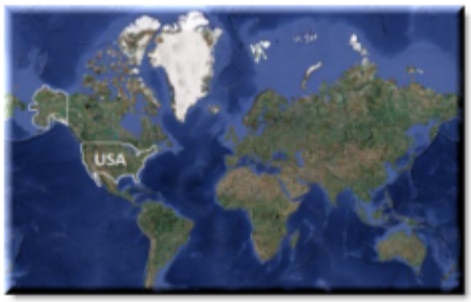

and on a world map

Where are the seven continents and the five oceans located on a world map?

The seven continents

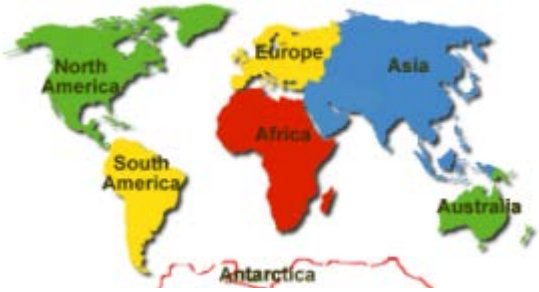

Locate North America, **South America**, **Europe, Asia, Africa, Australia,** and **Antarctica** on maps and globes.

The five oceans

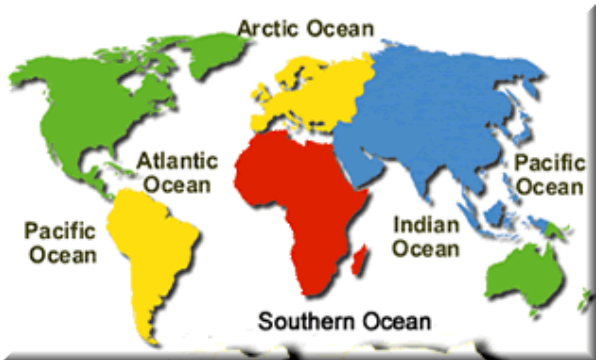

Locate the **Arctic** Ocean, the **Atlantic** Ocean, the **Indian** Ocean, the **Pacific** Ocean and the **Southern** Ocean on maps and globes.

STANDARD 2.4 Locate China and Egypt on world maps; compare the climate, land, and plant life of these regions; describe how people in these regions adapt to their environment

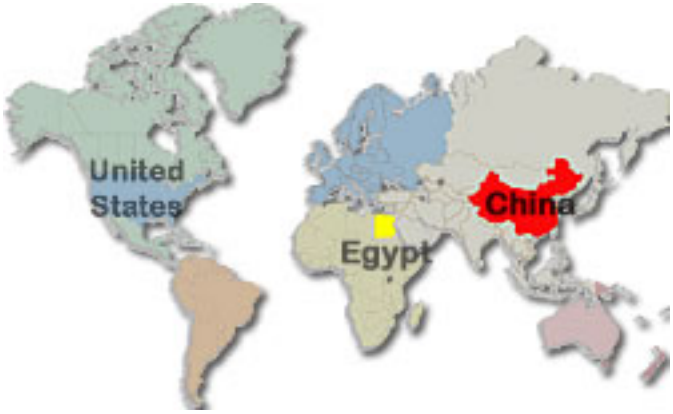

*Where are **China and Egypt** located on a **world map**?*

China is located in **Asia**. **Egypt** is located in **Africa.**
The **United States** is located in **North America** (see map)

Locate the **Huang He** in China

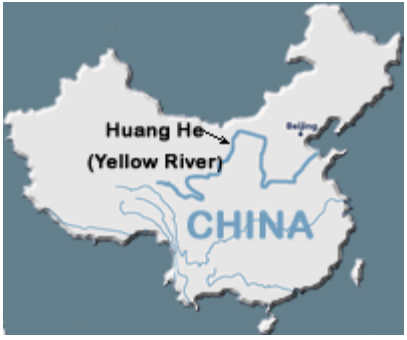

The **Nile River** in Egypt.

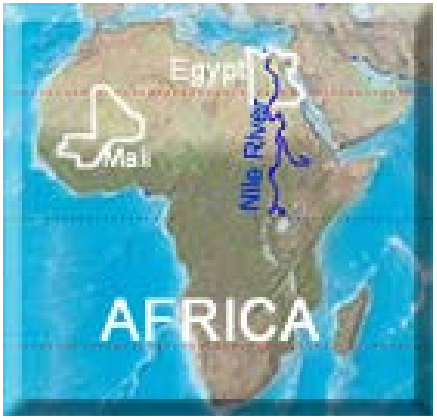

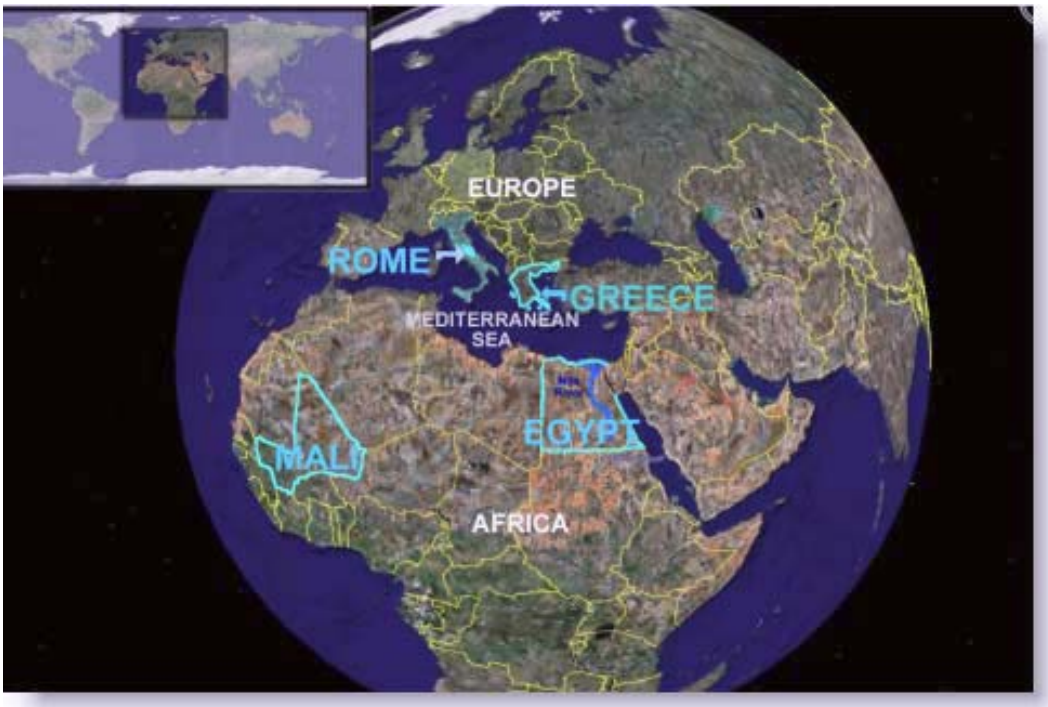

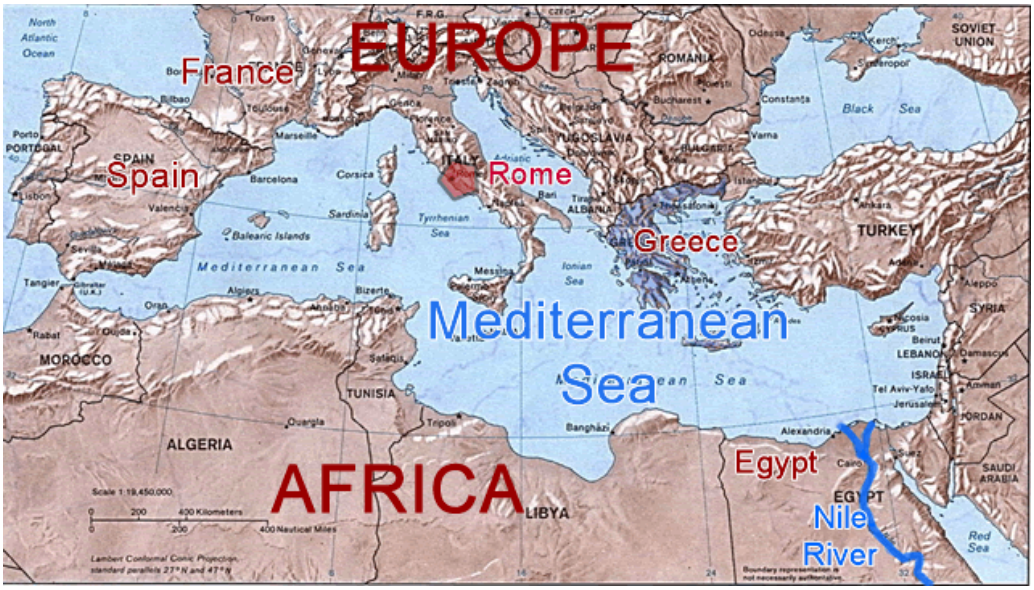

The empire of **Mali** was located in the **western** region of the continent of **Africa**.

Ancient Greece was located on a **peninsula**, with **mountains** and **hills** and was surrounded by many **islands** and the **Mediterranean Sea**. Greece had **limited rich soil.**

Ancient Rome was located next to a **river**. The **soil was limited** for farming. A variety of **trees** grew in ancient Rome.

Locate the James River, the **Mississippi** River, the **Rio Grande,** the **Appalachian** Mountains, the **Rocky** Mountains, and the general area of the **Great Lakes** on a United States map.

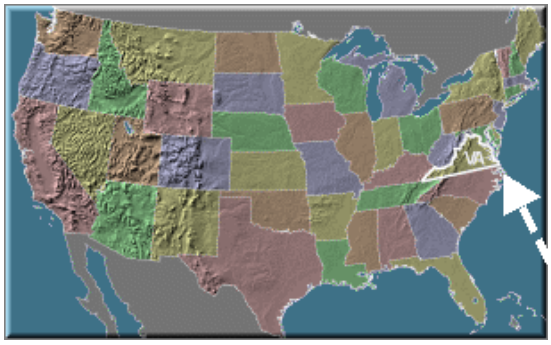

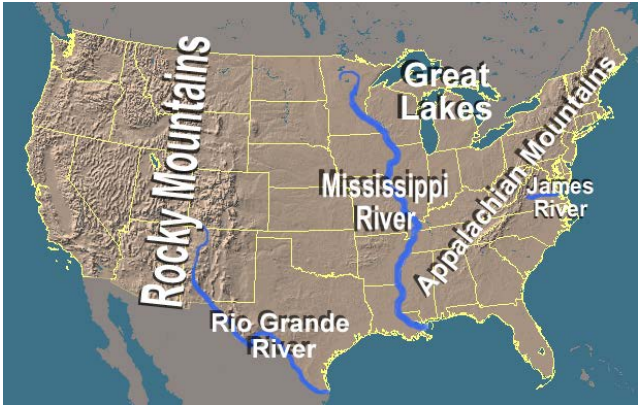

Locate Virginia on a U.S. map

On which continents are England, Spain, France, and the United States located? Where are the countries of Spain, England, and France located on a world map?

England, Spain, and France are located on the continent of **Europe.** The **United States** is located on the continent of **North America. (locate on map)**

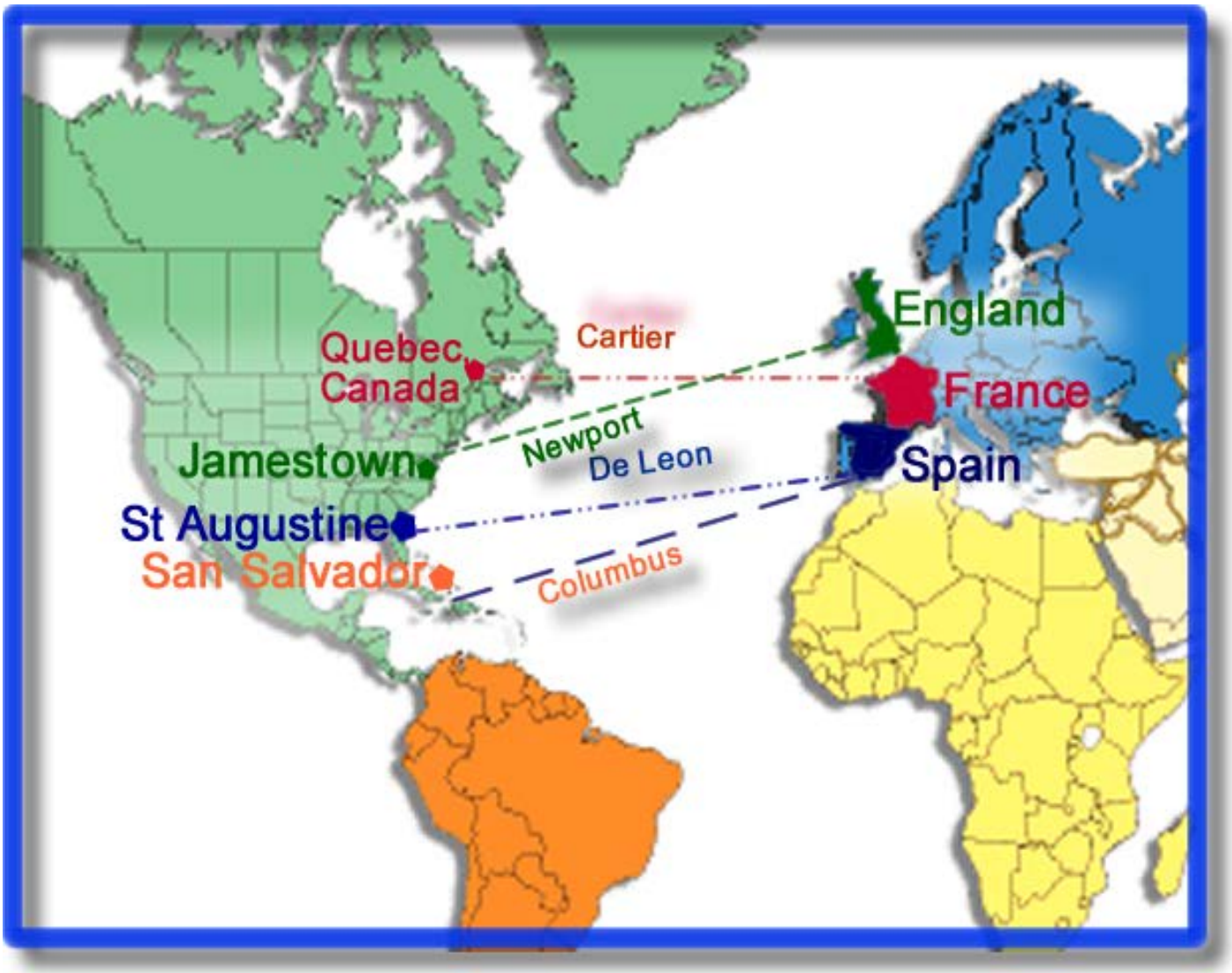

Where are the regions (general areas) of San Salvador in the Bahamas; St. Augustine, Florida; Quebec, Canada; and Jamestown, Virginia located on a map?

San Salvador is located in the general area of the **Bahamas. St. Augustine** is located in **northern Florida**. **Quebec** is located in **Canada**. **Jamestown** is located in **Virginia**. (locate on map)