VIRGINIA STANDARDS OF LEARNING

Spring 2007 Released Test

GRADE 3 HISTORY AND SOCIAL SCIENCE

Form H0117, Core 1

Property of the Virginia Department of Education

©2007 by the Commonwealth of Virginia, Department of Education, P.O. Box 2120, Richmond, Virginia 23218-2120. All rights reserved. Except as permitted by law, this material may not be reproduced or used in any form or by any means, electronic or mechanical, including photocopying or recording, or by any information storage or retrieval system, without written permission from the copyright owner. Commonwealth of Virginia public school educators may reproduce any portion of these released tests for non-commercial educational purposes without requesting permission. All others should direct their written requests to the Virginia Department of Education, Division of Student Assessment and School Improvement, at the above address or by e-mail to Student_Assessment@doe.virginia.gov.

Page 5, item 3: © Getty Image #AA021302
Page 19, item 22: © Royalty-Free/CORBIS Image #BUS20079
Page 23, item 29: © Getty Image #LS003378

DIRECTIONS

Read each question carefully and choose the best answer. Then mark the space on the answer document for the answer you have chosen.

SAMPLE

The word ancient means something that —

A will happen in the future
B happened long, long ago
C is happening now
D happened last week

1 Which American Indian (First American) tribe lived in what is now Virginia?

A Powhatan
B Apache
C Pueblo
D Sioux

2

January						
Sun.	Mon.	Tue.	Wed.	Thu.	Fri.	Sat.
						1
2	3	4	5	6	7	8
9	10	11	12	13	14	15
16	17	18	19	20	21	22
23	24	25	26	27	28	29
30	31					

Which American who worked to give people equal rights is remembered on this holiday?

F Martin Luther King, Jr.
G Thurgood Marshall
H Susan B. Anthony
J Rosa Parks

3

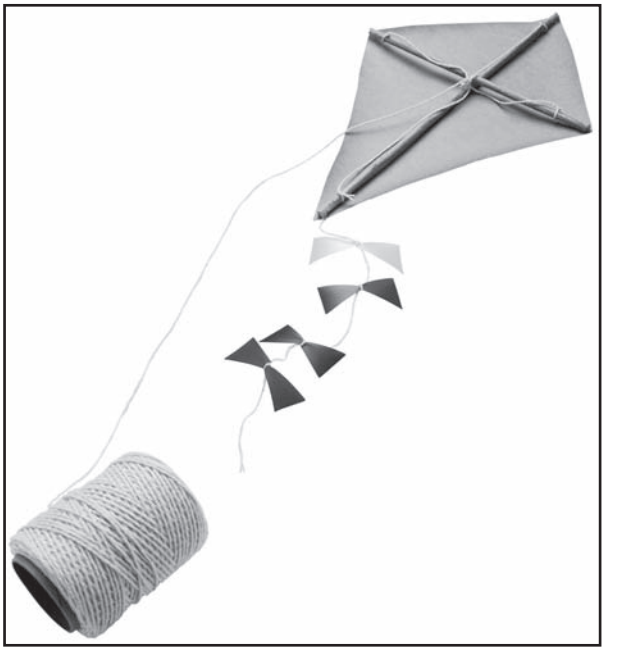

Who used this type of object in an experiment?

A Abraham Lincoln
B Benjamin Franklin
C Thomas Jefferson
D George Washington Carver

GO ON

4

Voting for Presidents of the United States

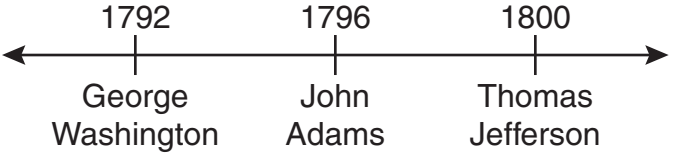

In this timeline, there is a new President every —

F four years
G six years
H eight years
J ten years

5

- Ali could see pyramids from his home.
- His father made papyrus.

Where did Ali live?

A Ancient Greece
B Ancient China
C Ancient Egypt
D Ancient Rome

6

1. Joseph is reading a book to his sister Fran.
2. The book is called A Friend in Virginia.
3. The book tells about Pocahontas, who was an American Indian (First American) girl who helped the Jamestown settlers.
4. Fran hopes that Joseph will read more books to her soon.

Which sentence describes something that happened in history?

F 1
G 2
H 3
J 4

7

- Wagons
- Trains
- Ships

These are examples of —

A supplies
B architecture
C directions
D transportation

8 An example of Greek architecture is the —

F

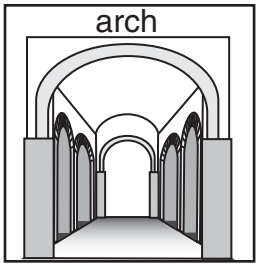

G

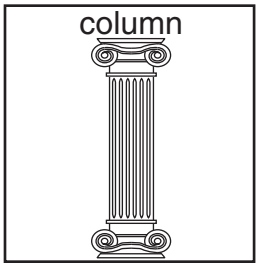

H

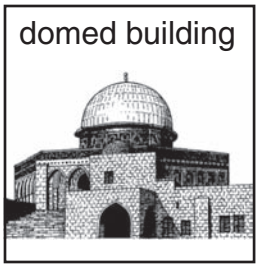

J

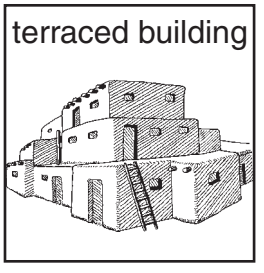

9 What was the oral tradition of Mali?

A Painting pictures
B Writing music
C Reading books
D Telling stories

10 In the empire of Mali, how was salt used?

F To wash clothes
G To preserve food
H To grow plants
J To make paper

11

Mr. Mackey's Classroom

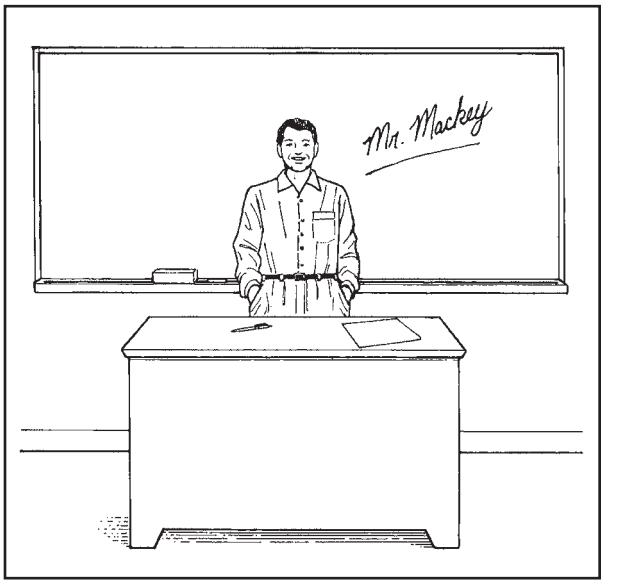

Which description tells where Mr. Mackey is standing?

A Above the desk and behind the blackboard
B Behind the desk and in front of the blackboard
C Beside the desk and below the blackboard
D In front of the desk and above the blackboard

12

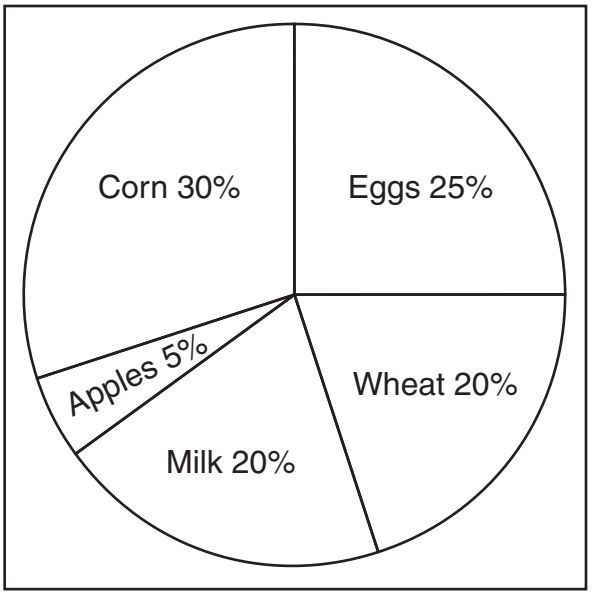

Products of Surville

Based on this circle graph, what type of community is Surville?

F Fishing
G Mining
H Farming
J Ranching

13

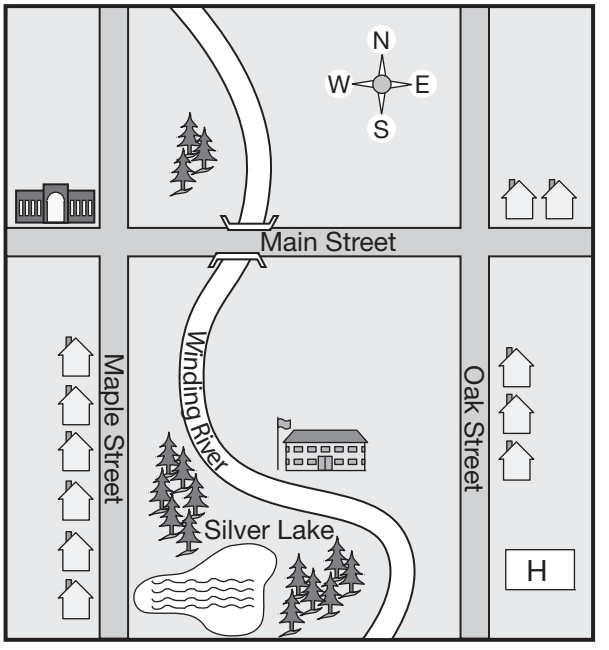

Townsville

Which symbol is between Winding River and Maple Street?

A 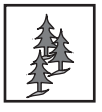

B 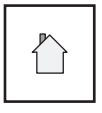

C 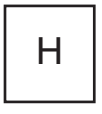

D 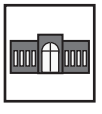

GO ON

14

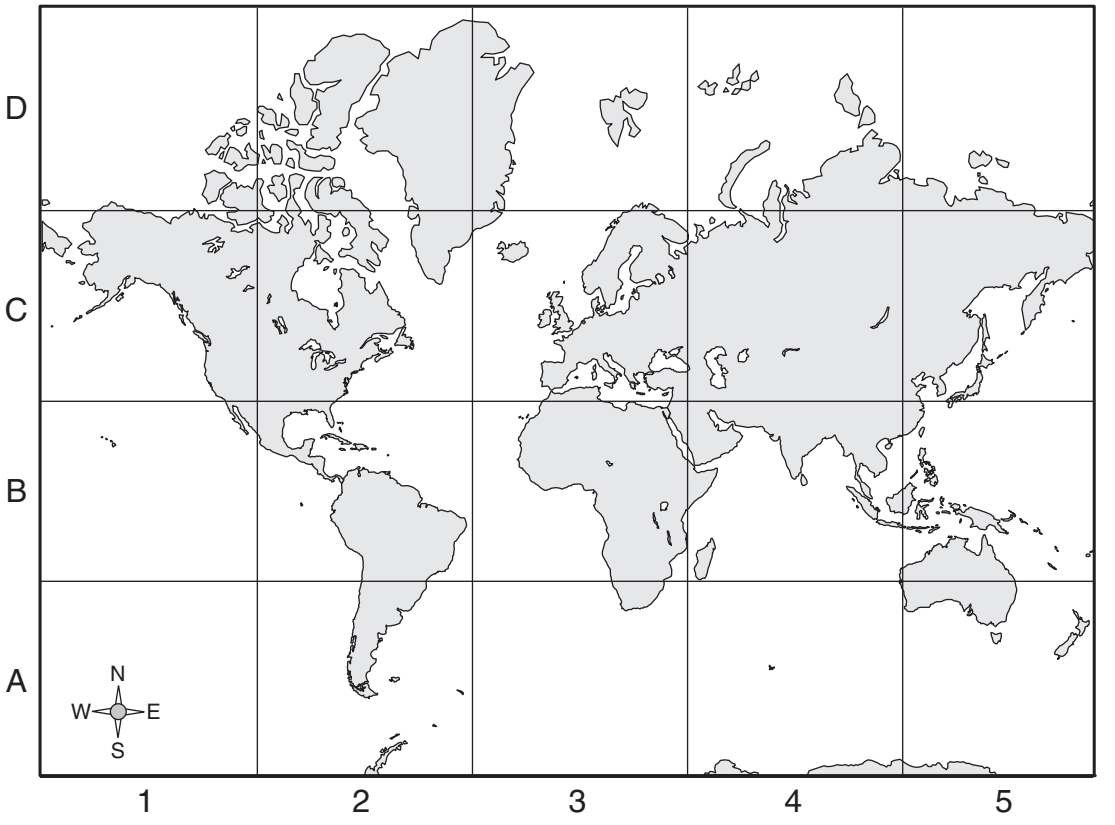

The World

Part of which continent is in C5?

F Africa
G Antarctica
H Asia
J Australia

GO ON

15

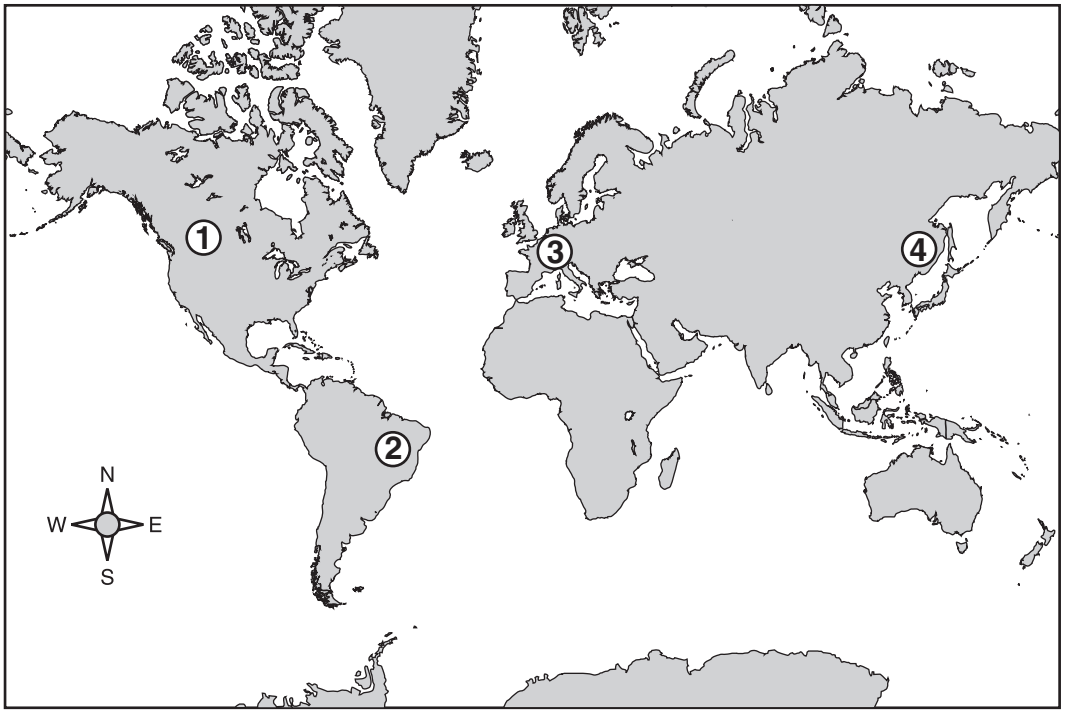

The World

Which number is on France?

A 1
B 2
C 3
D 4

GO ON

16

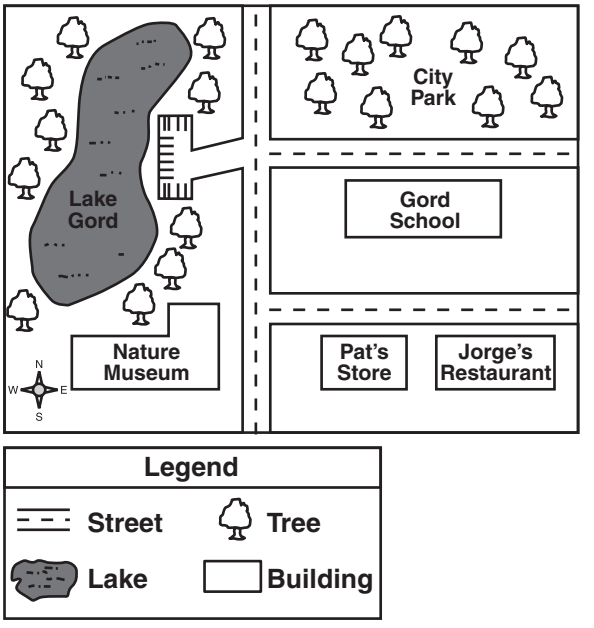

Gordville

Where is the museum in this map?

F North of the school

G East of the store

H South of the lake

J East of the park

GO ON

17

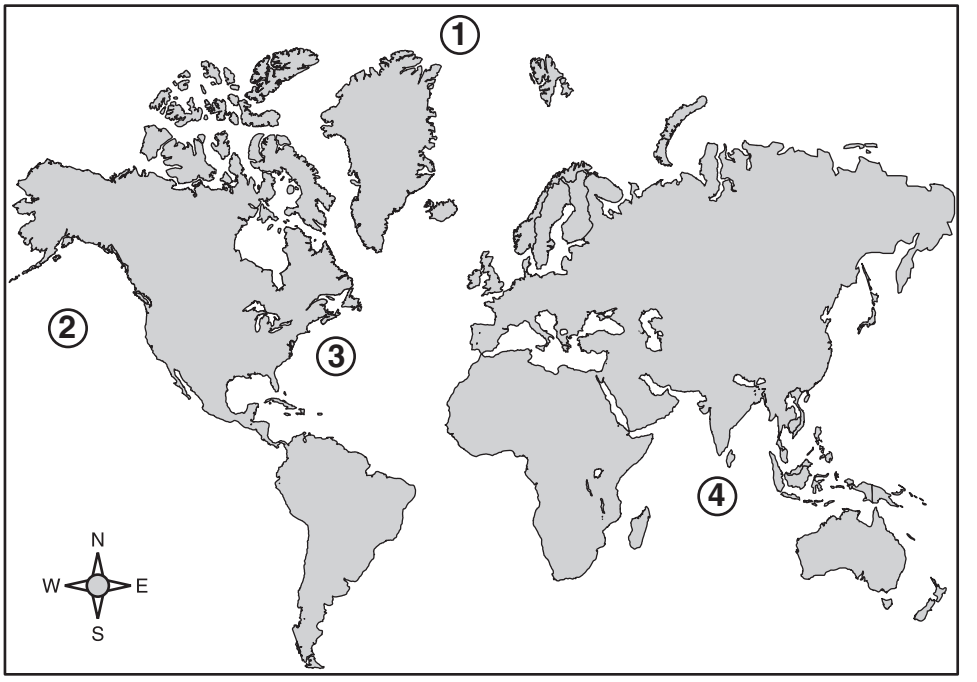

The World

Which number on this map shows where the Indian Ocean is located?

A 1
B 2
C 3
D 4

18 How can you find the capital city on a map of Virginia?

F It has the longest name.
G It is the biggest city.
H It has a special symbol.
J It is the oldest city.

GO ON

19

Map Legend

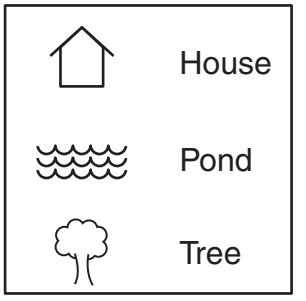

Brian is using this map legend in a map showing where he lives. There is a pond east of Brian's house. There is a tree north of his house. Which map shows the location of Brian's house?

A

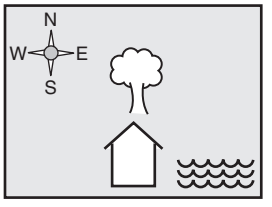

B

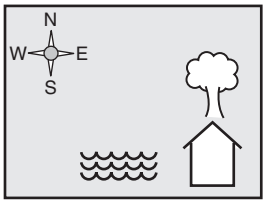

C

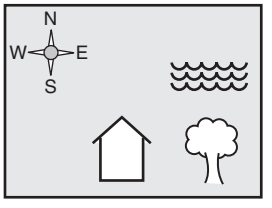

D

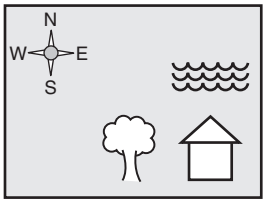

20

- England
- France
- Spain

Pictures of these countries could be found in a book about the continent of —

F North America
G Africa
H Europe
J South America

21 Which is an example of a person saving for the future?

A Getting money from a bank
B Buying food for the week
C Putting money in the bank
D Getting new toys at the store

22

Woman at Work

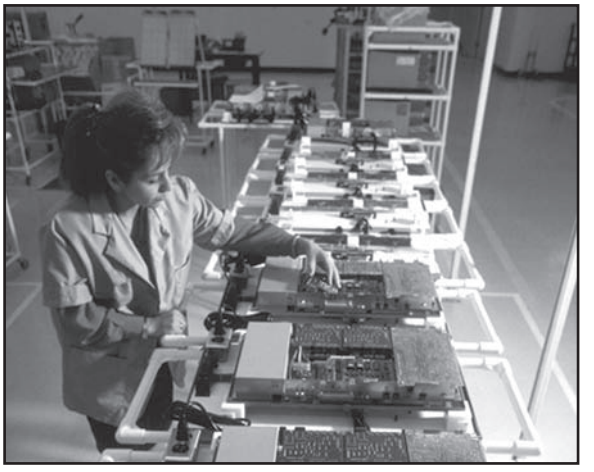

This picture of a woman working shows an example of a —

F buyer
G consumer
H trader
J producer

23 Because resources are limited, MOST people —

A always get everything they want
B must choose among the things they want
C will trade to get everything they want
D produce the goods they want

24 Doctors, mail carriers, and teachers all provide —

F products
G services
H ideas
J goods

25

Job	Number of People
Cook	☺ ☺ ☺
Teacher	☺
Farmer	☺ ☺ ☺ ☺
Doctor	☺ ☺

Key: ☺ = 1 person

Trina asked some people about their jobs. She put their answers in this table. There are four people with the same job. What do these people do at work?

A They make healthy meals.
B They help students.
C They grow crops.
D They help the sick.

26 When farmers, builders, and miners are doing their jobs, they are examples of —

F human resources
G economic scarcity
H opportunity cost
J economic consumers

27 George and Mac want to barter. What do they need?

A Something to trade
B Money
C Something to sell
D Savings

28

Student Name	Goal
Salvi	Puts his newspaper money in his checking account
Teresa	Trades her baseball bat for Salvi's golf club
Anna	Buys a new bicycle helmet today
Justin	Puts his money in his piggybank

Look at the chart. Who exchanged money for a good?

F Salvi
G Teresa
H Anna
J Justin

GO ON

29

Rings

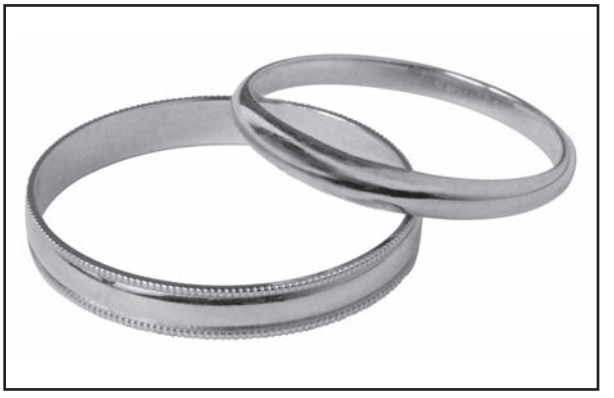

Which natural resource was used to make these goods?

A Oil
B Coal
C Cotton
D Gold

GO ON

30

Economic Exchanges

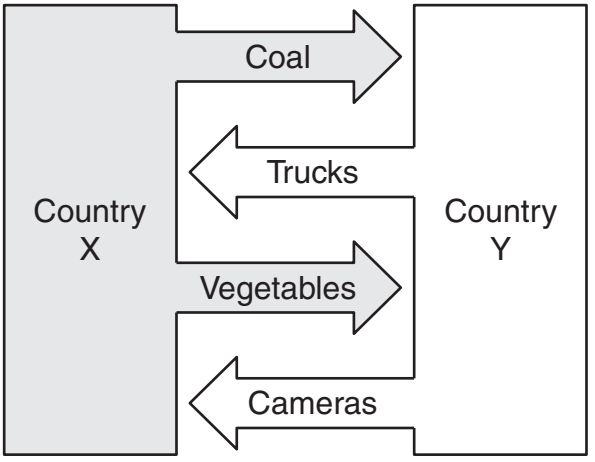

This picture shows how countries X and Y trade with each other. What are the economic specializations of country Y?

F Coal and trucks
G Vegetables and cameras
H Coal and vegetables
J Trucks and cameras

31 Which of the following shows that Sam is careful to take care of his belongings when he gets to school?

A He sits down at his desk.
B He says hello to the teacher.
C He gets a drink of water.
D He hangs up his coat.

32 How are the Statue of Liberty and the Washington Monument alike?

F Both of them are patriotic symbols.
G Both of them are located in New York.
H Both of them are symbols of our Presidents.
J Both of them have a torch.

33 Mr. Churi tries to set a good example for his children by working hard at his job. How can Mr. Churi's children BEST follow his example?

A By doing their schoolwork well
B By eating their vegetables
C By playing their music quietly
D By sharing their toys

34 Who was the African-American minister who worked for equal rights for all people?

F Jackie Robinson
G George Washington Carver
H Thurgood Marshall
J Martin Luther King, Jr.

35 Joe lends his bicycle to Sam for a trip. As a good citizen, Sam should —

A take the bicycle and paint it for Joe
B leave Joe's bicycle out in the rain
C keep Joe's bicycle in a safe place
D keep the bicycle and buy Joe another one

36

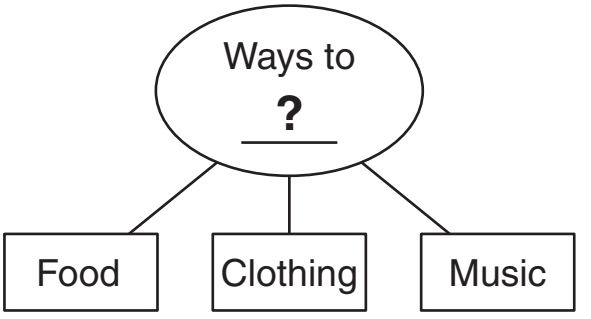

Which words complete this web?

F Protect Property
G Enjoy Diversity
H Practice Honesty
J Respect Government

37 Which holiday in May honors those who died in all wars?

A Memorial Day
B Flag Day
C Veterans' Day
D Independence Day

38 Why do people say the Pledge of Allegiance?

F To show respect to the flag
G To tell about the history of the flag
H To explain the meaning of the flag
J To remember the colors of the flag

39

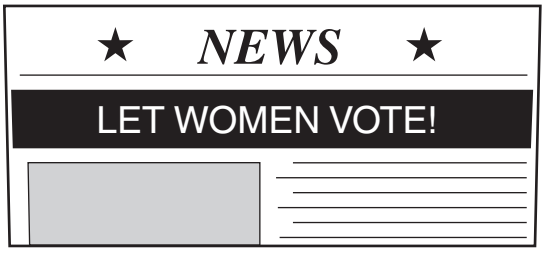

This headline tells about the work of —

A Helen Keller
B Rosa Parks
C Betsy Ross
D Susan B. Anthony

40

Bicycles May **NOT** Be Ridden
on the Sidewalk

$50 fine–City Law 0736

What is the purpose of this law?

F To make people walk
G To keep people safe
H To make traffic stop
J To keep roads clean

Answer Key-3033-H0117

Test Sequence Number	Correct Answer	Reporting Category	Reporting Category Description
1	A	001	History
2	F	001	History
3	B	001	History
4	F	001	History
5	C	001	History
6	H	001	History
7	D	001	History
8	G	001	History
9	D	001	History
10	G	001	History
11	B	002	Geography
12	H	002	Geography
13	A	002	Geography
14	H	002	Geography
15	C	002	Geography
16	H	002	Geography
17	D	002	Geography
18	H	002	Geography
19	A	002	Geography
20	H	002	Geography
21	C	003	Economics
22	J	003	Economics
23	B	003	Economics
24	G	003	Economics
25	C	003	Economics
26	F	003	Economics
27	A	003	Economics
28	H	003	Economics
29	D	003	Economics
30	J	003	Economics
31	D	004	Civics
32	F	004	Civics
33	A	004	Civics
34	J	004	Civics
35	C	004	Civics
36	G	004	Civics
37	A	004	Civics
38	F	004	Civics
39	D	004	Civics
40	G	004	Civics

Grade 3 History, Core 1

If you get this many items correct:		Then your converted scale score is:
0		000
1		071
2		125
3		158
4		182
5		202
6		218
7		233
8		246
9		258
10		269
11		279
12		289
13		298
14		307
15		316
16		325
17		333
18		341
19		350
20		358
21		366
22		374
23		383
24		391
25		**400**
26		409
27		418
28		428
29		438
30		448
31		460
32		472
33		485
34		**500**
35		517
36		537
37		562
38		596
39		600
40		600